Perimeter of a Quadrilateral

Find the perimeter of each quadrilateral.

1)

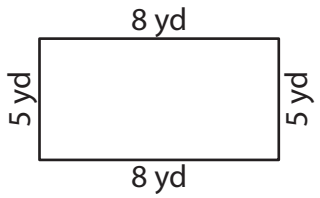

Perimeter = _____

2)

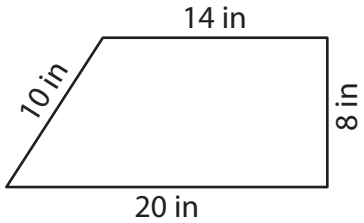

Perimeter = _____

3)

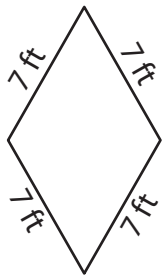

Perimeter = _____

4)

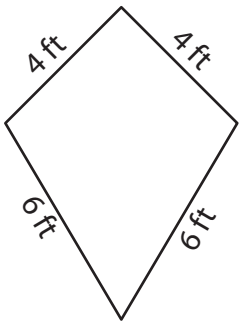

Perimeter = _____

5)

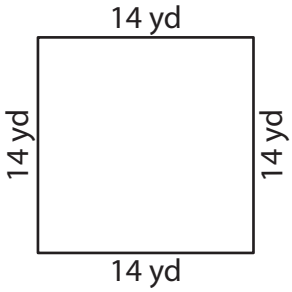

Perimeter = _____

6)

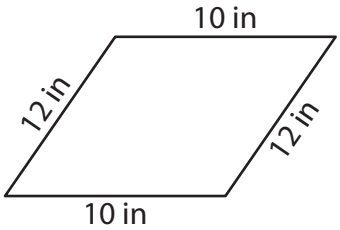

Perimeter = _____

7)

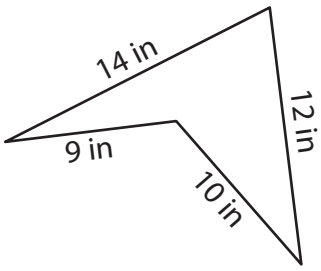

Perimeter = _____

8)

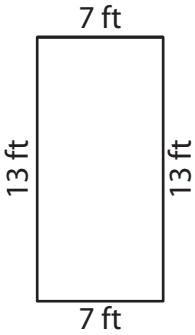

Perimeter = _____

9)

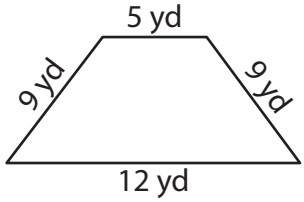

Perimeter = _____

Perimeter of a Quadrilateral

Answer key

Find the perimeter of each quadrilateral.

1)

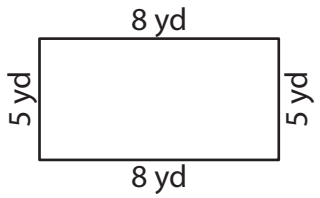

Perimeter = **26 yd**

2)

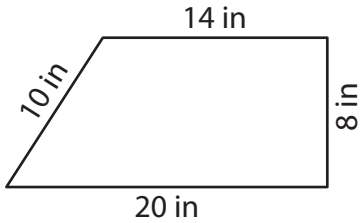

Perimeter = **52 in**

3)

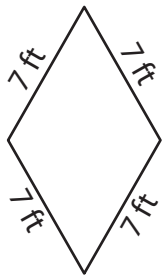

Perimeter = **28 ft**

4)

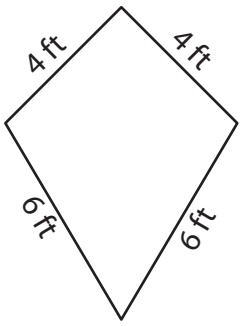

Perimeter = **20 ft**

5)

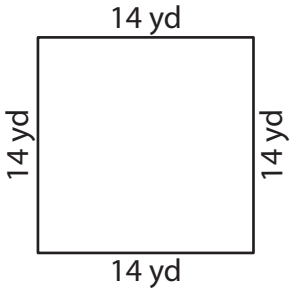

Perimeter = **56 yd**

6)

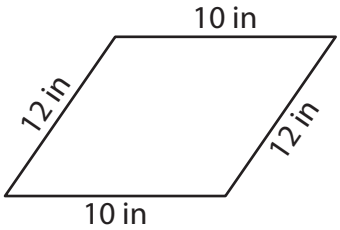

Perimeter = **44 in**

7)

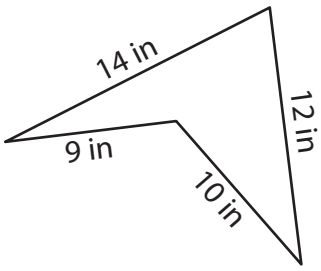

Perimeter = **45 in**

8)

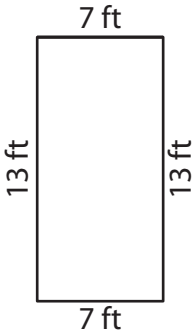

Perimeter = **40 ft**

9)

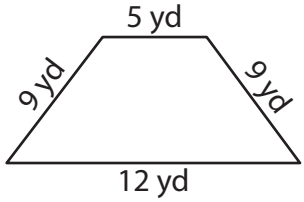

Perimeter = **35 yd**