Perimeter of a Square

Find the perimeter of each square.

1)

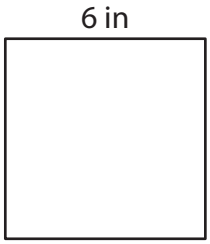

Perimeter = _____

2)

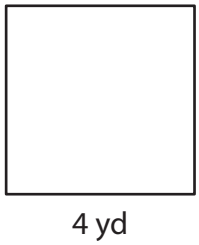

Perimeter = _____

3)

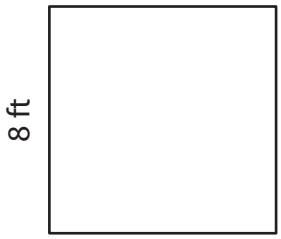

Perimeter = _____

4)

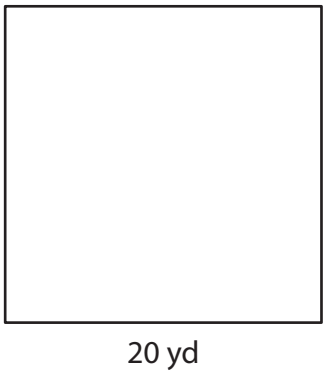

Perimeter = _____

5)

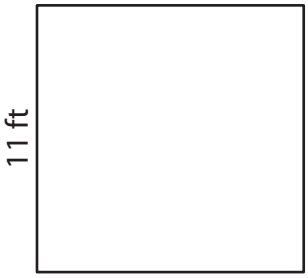

Perimeter = _____

6)

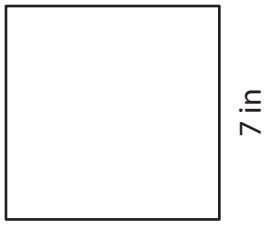

Perimeter = _____

7)

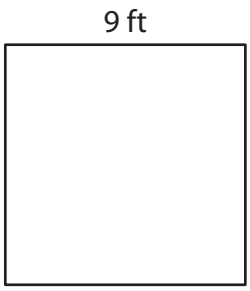

Perimeter = _____

8)

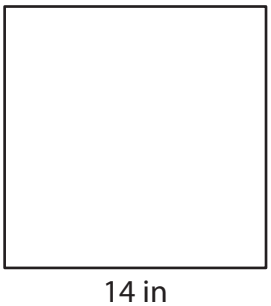

Perimeter = _____

9)

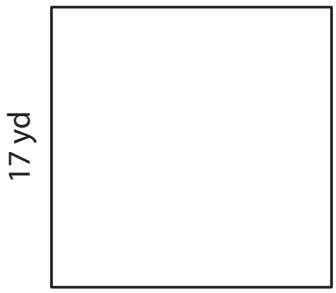

Perimeter = _____

Perimeter of a Square

Answer key

Find the perimeter of each square.

1)

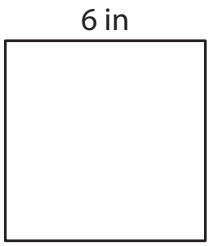

Perimeter = 24 in

2)

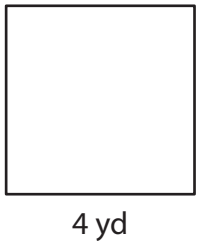

Perimeter = 16 yd

3)

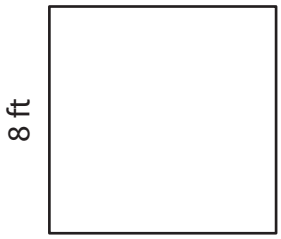

Perimeter = 32 ft

4)

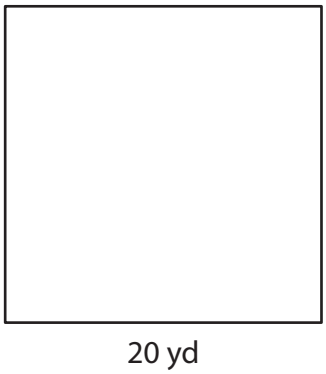

Perimeter = 80 yd

5)

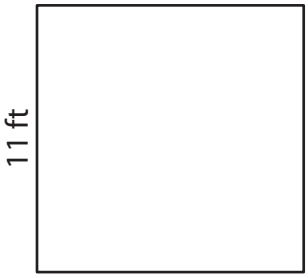

Perimeter = 44 ft

6)

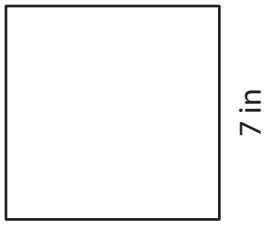

Perimeter = 28 in

7)

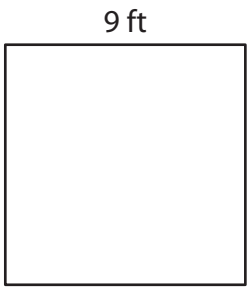

Perimeter = 36 ft

8)

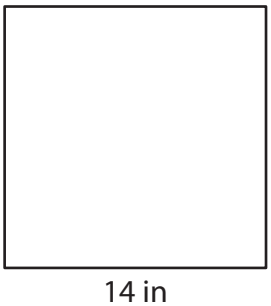

Perimeter = 56 in

9)

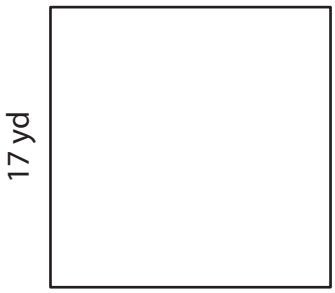

Perimeter = 68 yd