Perimeter of a Trapezoid

Find the perimeter of each trapezoid.

1)

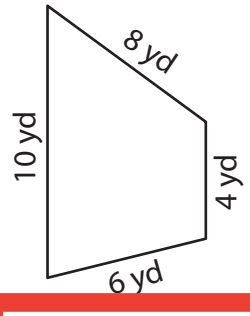

2)

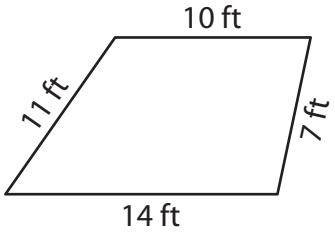

3)

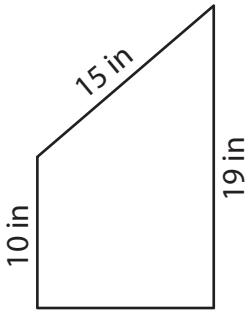

Per

4)

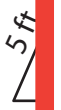

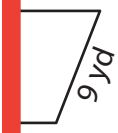

Per

Preview

Become a member to unlock unrestricted access to both printable and online worksheets.

www.tutoringhour.com

7)

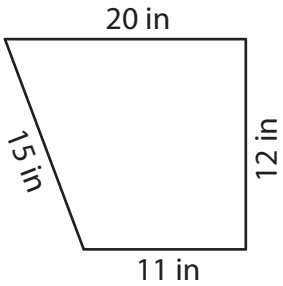

8)

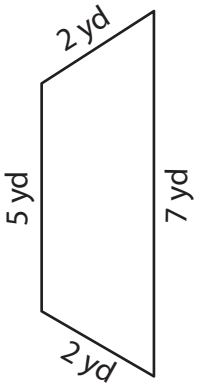

9)

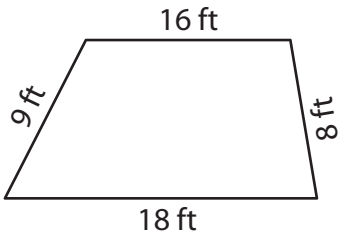

Perimeter = _____

Perimeter = _____

Perimeter = _____