Polygons | Finding the Side Lengths

Find the side length of each regular polygon.

1)

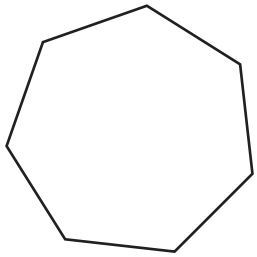

2)

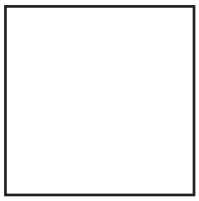

3)

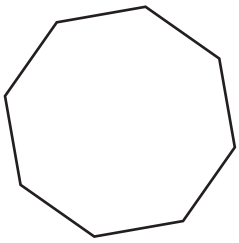

N

Leng

4)

N

Leng

Preview

Become a member to unlock unrestricted access to both printable and online worksheets.

www.tutoringhour.com

7)

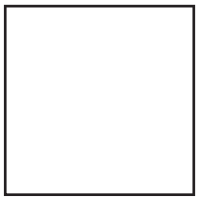

Perimeter = 160 in

Number of sides = _____

Length of each side = _____

8)

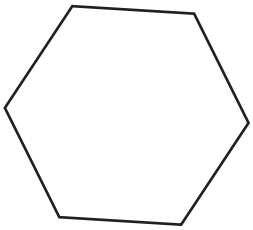

Perimeter = 204 ft

Number of sides = _____

Length of each side = _____

9)

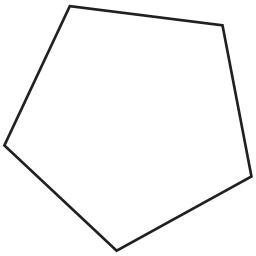

Perimeter = 140 yd

Number of sides = _____

Length of each side = _____