Polygons | Finding the Unknown Sides

Find the value of x, and the length of the unknown sides.

1)

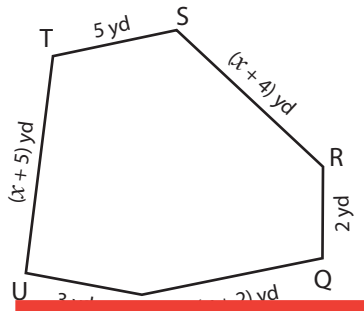

2)

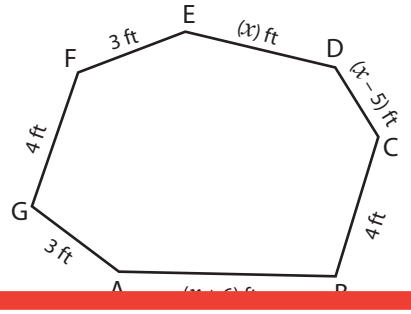

3)

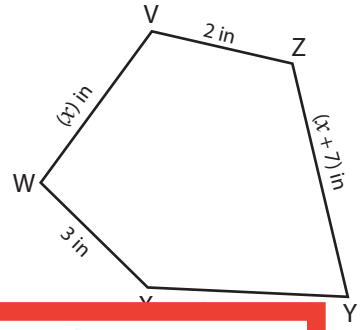

P

PQ =

;

Preview

Become a member to unlock unrestricted access to both printable and online worksheets.

www.tutoringhour.com

4)

B

P

AB =

;

7)

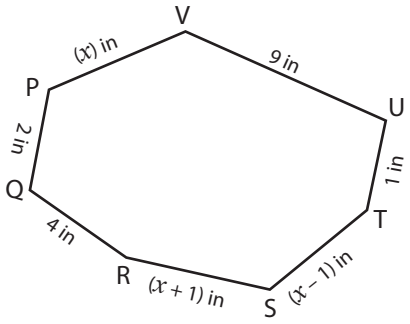

Perimeter = 34 in; x = _____;

ST = _____; PV = _____; RS = _____

8)

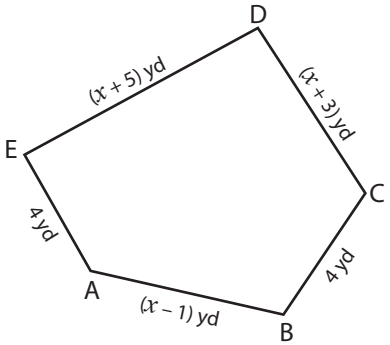

Perimeter = 51 yd; x = _____;

AB = _____; CD = _____; DE = _____

9)

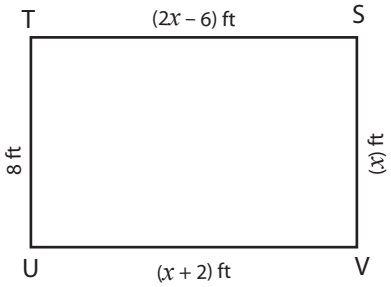

Perimeter = 36 ft; x = _____;

UV = _____; VS = _____; ST = _____