Perimeter of a Quadrilateral

Find the value of x. Figure out the length of each unknown side.

1)

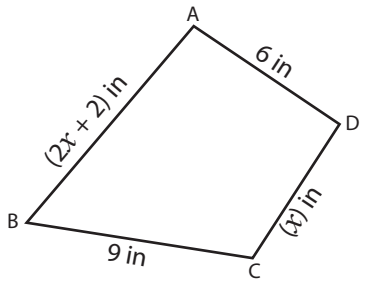

2)

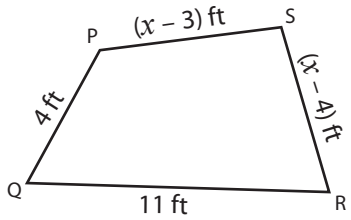

3)

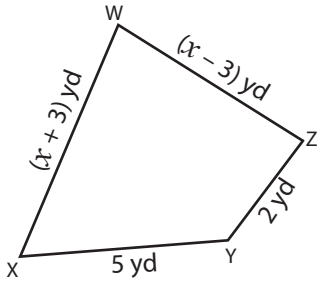

Pe ____;

A ____

4)

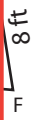

Preview

Become a member to unlock unrestricted access to both printable and online worksheets.

www.tutoringhour.com

Per ____;

N ____

7)

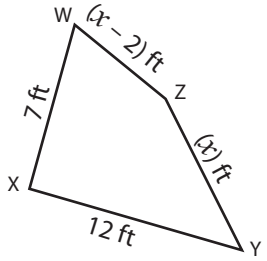

Perimeter = 25 ft; x = _____;

YZ = _____; WZ = _____

8)

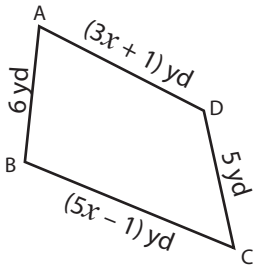

Perimeter = 27 yd; x = _____;

BC = _____; AD = _____

9)

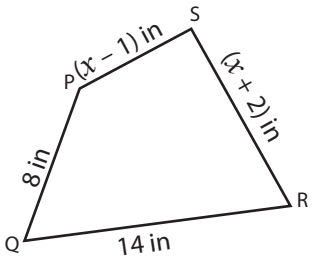

Perimeter = 39 in; x = _____;

RS = _____; PS = _____