Perimeter of a Quadrilateral

Find the value of x. Figure out the length of each unknown side.

1)

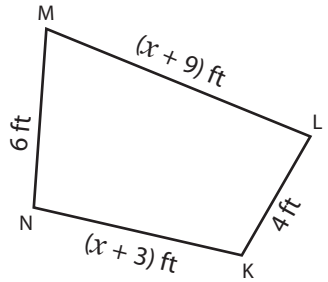

2)

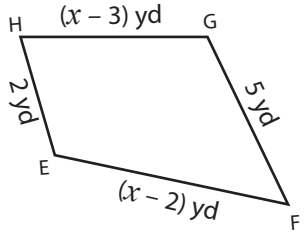

3)

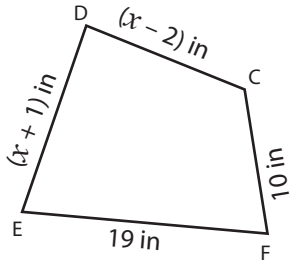

Pe ____;

L ____

4)

Preview

Become a member to unlock unrestricted access to both printable and online worksheets.

www.tutoringhour.com

R

Per ____;

W ____

7)

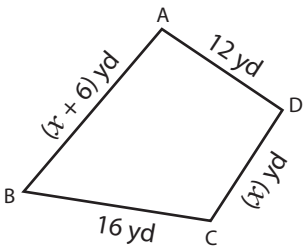

Perimeter = 56 yd; x = _____;

AB = _____; CD = _____

8)

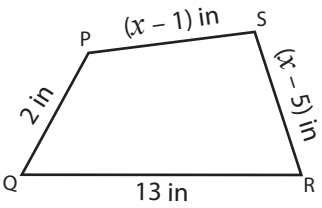

Perimeter = 25 in; x = _____;

PS = _____; RS = _____

9)

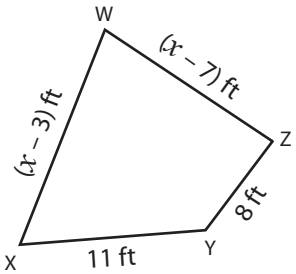

Perimeter = 49 ft; x = _____;

WX = _____; WZ = _____