Perimeter of a Rectangle

Find the perimeter of each rectangle.

1)

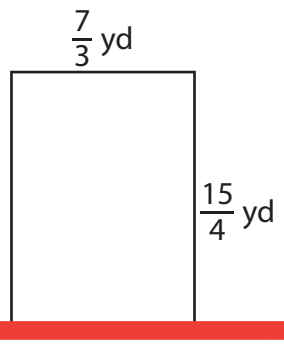

2)

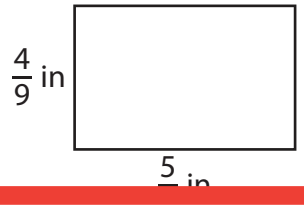

3)

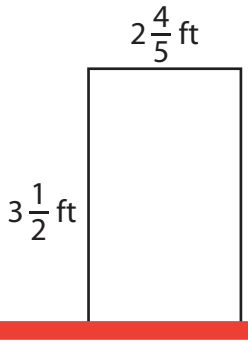

Perim

4)

Perim

Preview

Become a member to unlock unrestricted access to both printable and online worksheets.

www.tutoringhour.com

7)

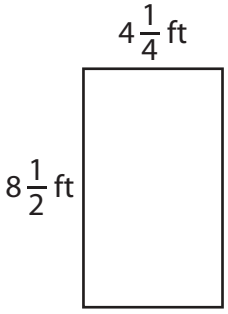

8)

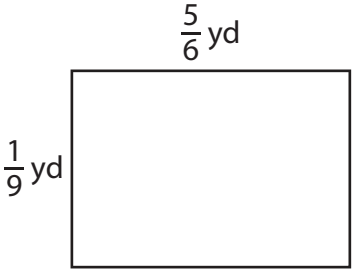

9)

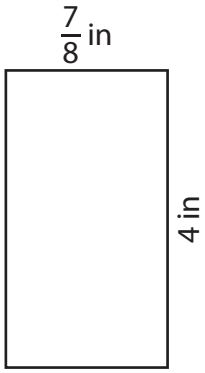

Perimeter = _____ Perimeter = _____ Perimeter = _____