# Perimeter of a Square

Find the perimeter of each square.

1)

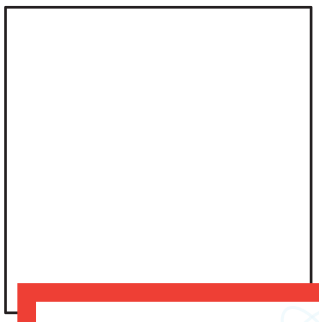

Per

2)

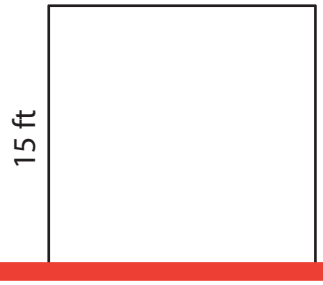


3)

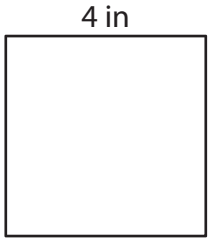


4)

Per

Preview

Become a member to unlock unrestricted access to both printable and online worksheets.

www.tutoringhour.com

7)

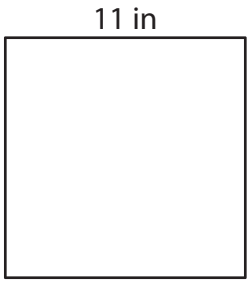


Perimeter = _____

8)

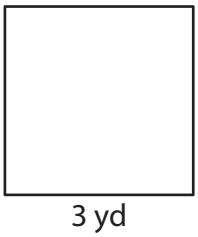


Perimeter = _____

9)

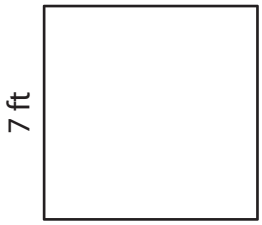


Perimeter = _____