Perimeter of a Square

Find the perimeter of each square.

1)

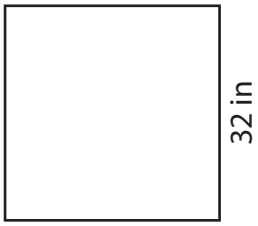

2)

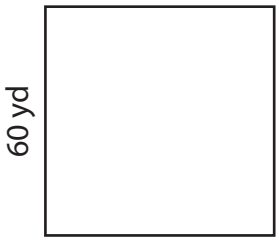

3)

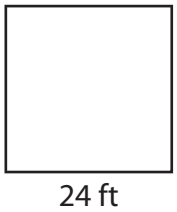

Per

4)

Per

Preview

Become a member to unlock unrestricted access to both printable and online worksheets.

www.tutoringhour.com

7)

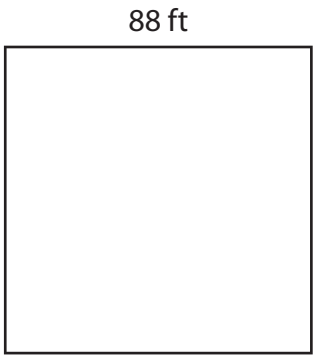

Perimeter = _____

8)

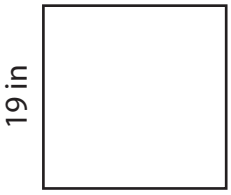

Perimeter = _____

9)

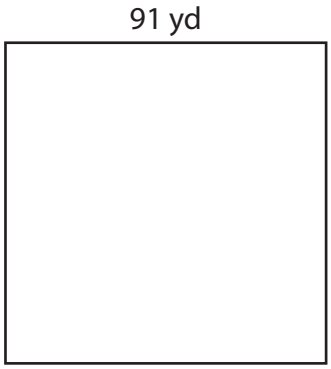

Perimeter = _____