Push and Pull

Identify the force used in each picture as a push or a pull, and predict if it will start or stop the motion. Check your answers.

1)

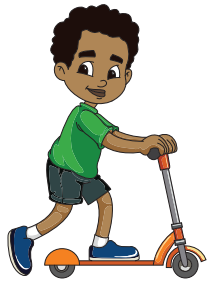

☐ Push ☐ Pull

☐ Start ☐ Stop

2)

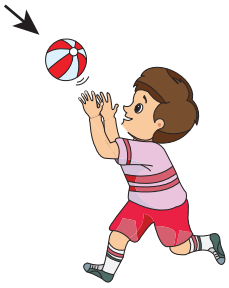

☐ Push ☐ Pull

☐ Start ☐ Stop

3)

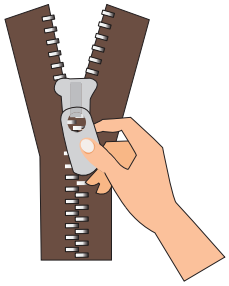

☐ Push ☐ Pull

☐ Start ☐ Stop

4)

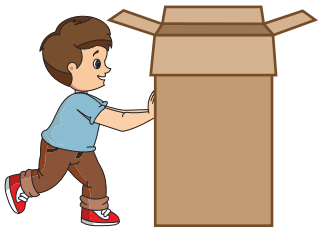

☐ Push ☐ Pull

☐ Start ☐ Stop

5)

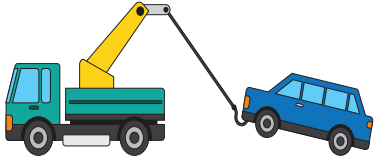

☐ Push ☐ Pull

☐ Start ☐ Stop