# Rock Cycle

Identify and number the rock cycle stages from 1 to 6.

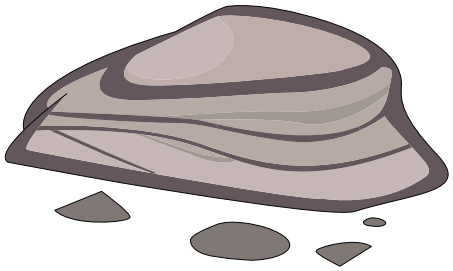

metamorphic rock

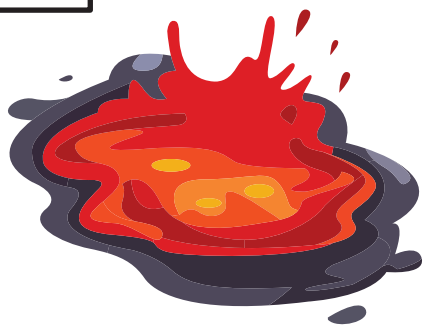

magma

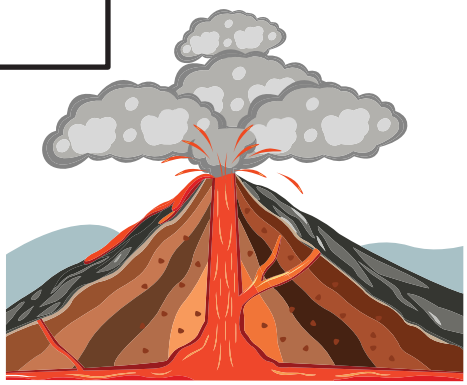

volcanic eruption

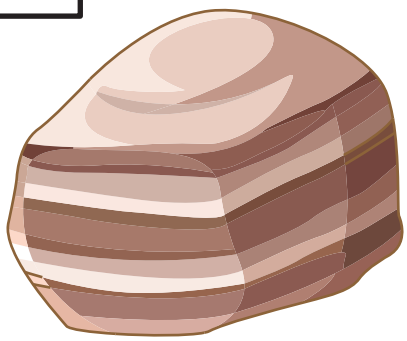

sedimentary rock

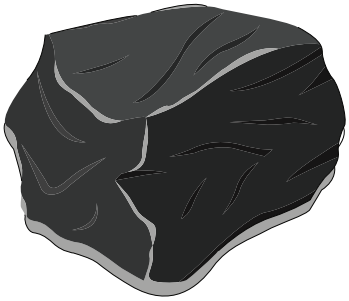

igneous rock

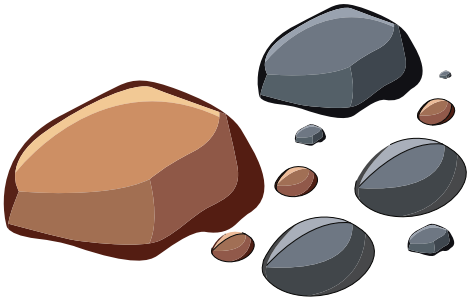

sediment