Simple Machines

Identify which of the three pictures in each set is an example of the given simple machine and check your answer.

1)

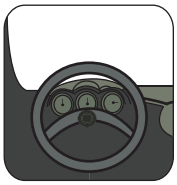

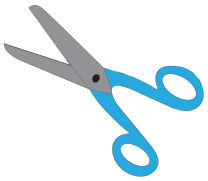

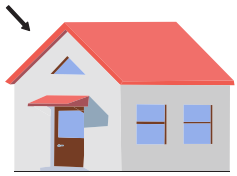

lever

2)

3)

4)

Preview

Become a member to unlock unrestricted access to both printable and online worksheets.

www.tutoringhour.com

5)

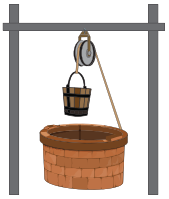

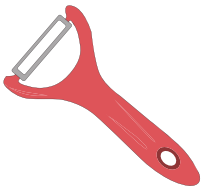

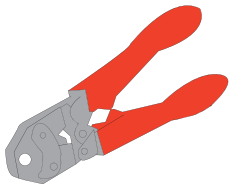

wedge

6)

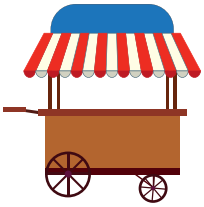

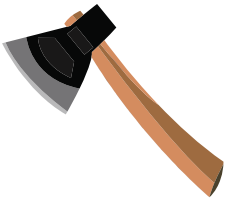

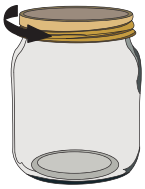

wheel and axle