Skip Counting by 4s

A) Skip count by 4s, and find the total number of items.

1) 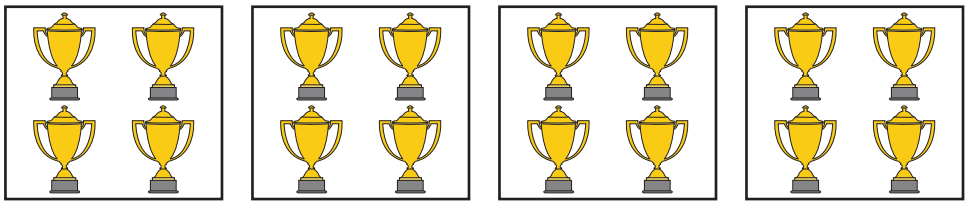 _____

2) 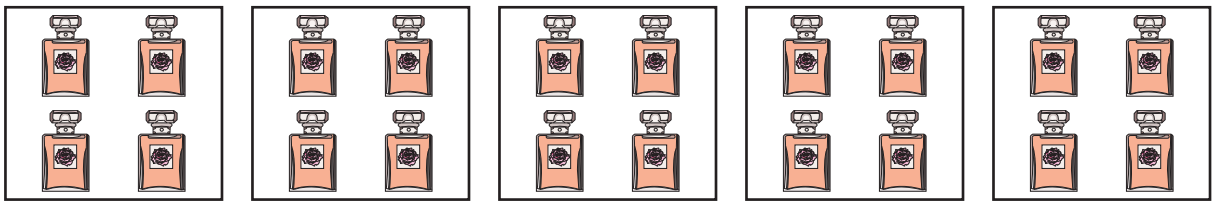 _____

3) 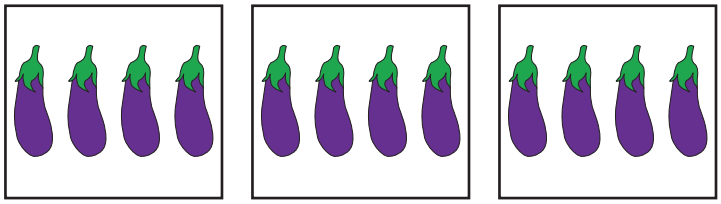 _____

B) Skip count by 4s, and write the missing numbers.

1)	8	12			24
2)	24	28	32		
3)	12	16		24	
4)	4	8			20