Surface Area of 3D Figures Using Nets

Count the squares and find the surface area of each shape represented by its net.

□ = 1 in^2

1)

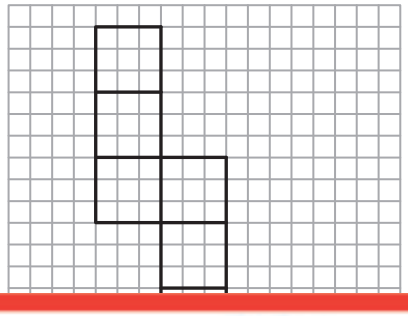

Cube

2)

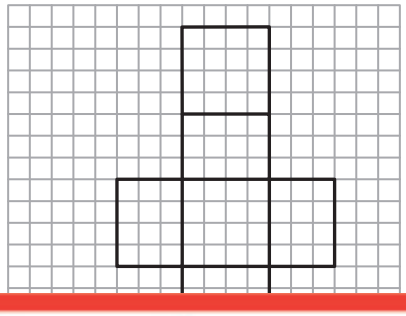

Rectangular Prism

Su

3) Tr

Su

Preview

Become a member to unlock unrestricted access to both printable and online worksheets.

www.tutoringhour.com

5)

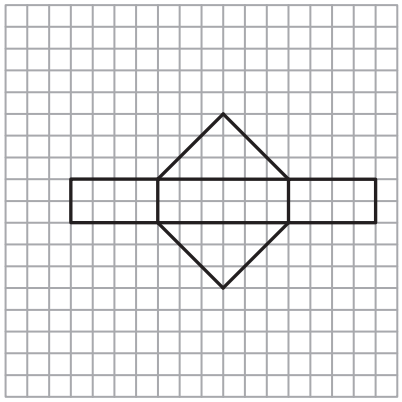

Triangular Prism

Surface Area = _____

6)

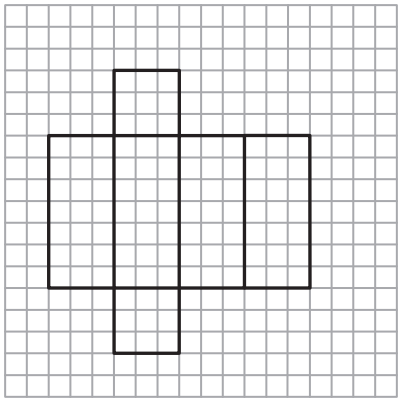

Rectangular Prism

Surface Area = _____