Surface Area of 3D Figures Using Nets

Identify the shape represented by each net. Count the squares and find the surface area.

□ = 1 ft^2

1)

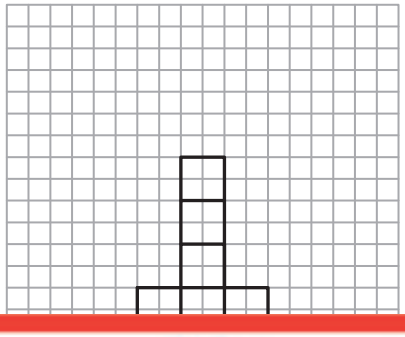

2)

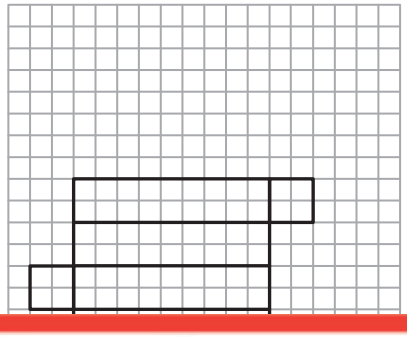

3)

Preview

Become a member to unlock unrestricted access to both printable and online worksheets.

www.tutoringhour.com

5)

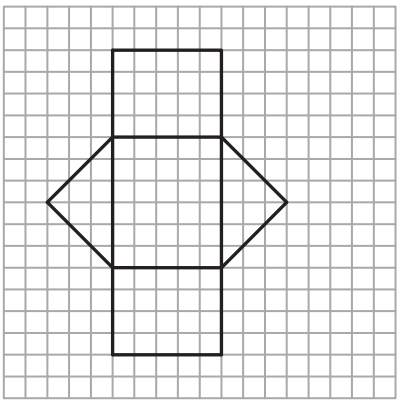

Shape: _____

Surface Area: _____

6)

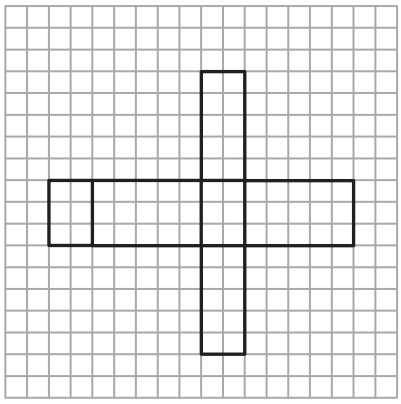

Shape: _____

Surface Area: _____