Surface Area of a Rectangular Prism

Find the surface area of each rectangular prism.

1)

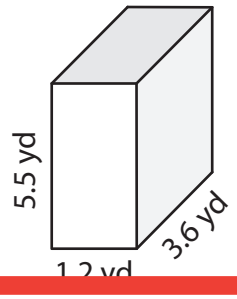

2)

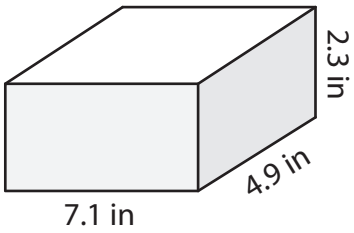

3)

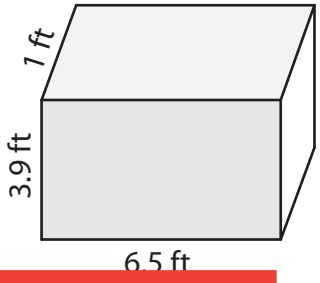

Preview

Become a member to unlock unrestricted access to both printable and online worksheets.

www.tutoringhour.com

4)

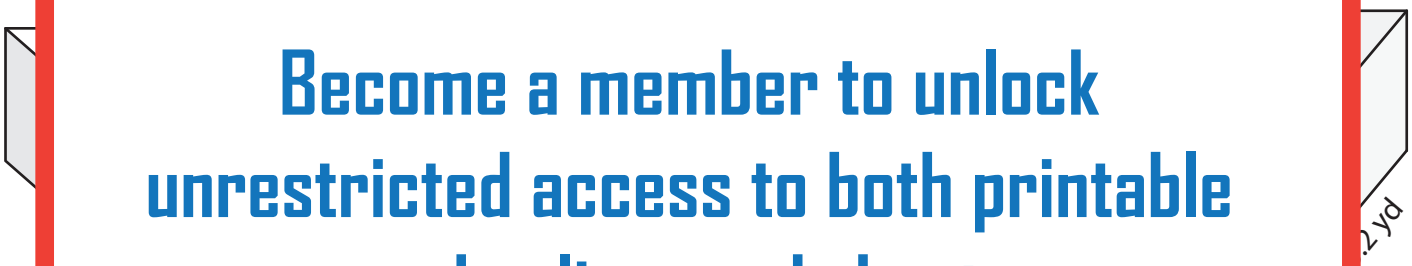

7)

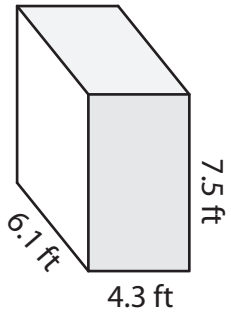

8)

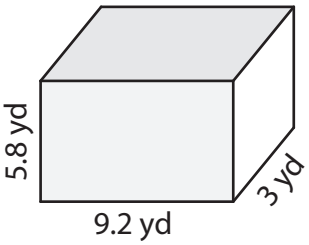

9)

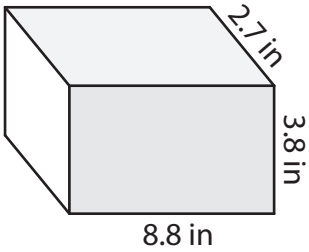