Symmetry

Draw the other half of each symmetrical shape.

1)

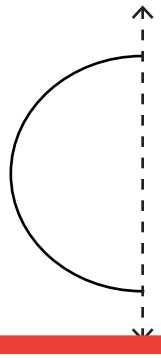

2)

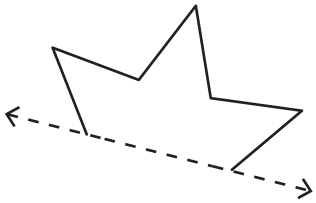

3)

5)

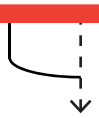

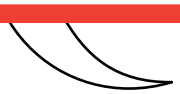

Preview

Become a member to unlock unrestricted access to both printable and online worksheets.

www.tutoringhour.com

7)

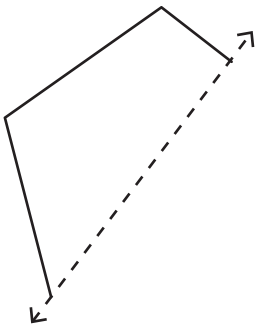

8)

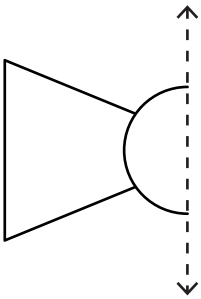