Symmetry

Draw lines of symmetry on each picture. Count and write the number of lines of symmetry you see.

1)

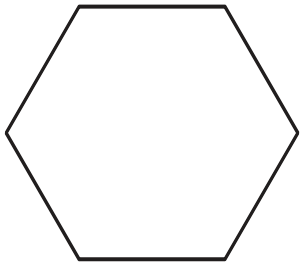

_____

2)

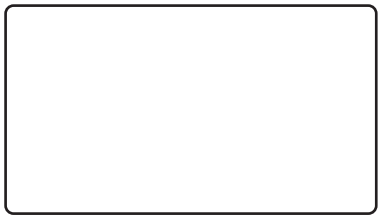

_____

3)

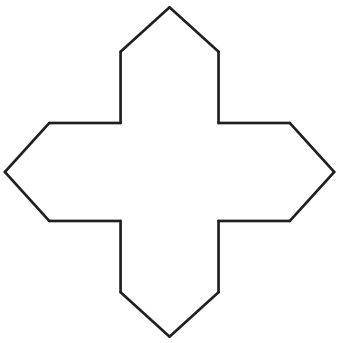

_____

4)

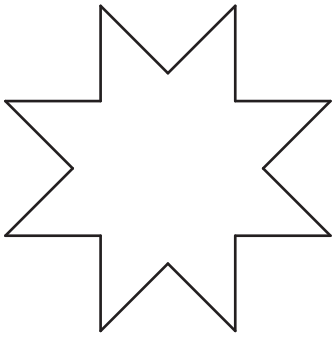

_____

5)

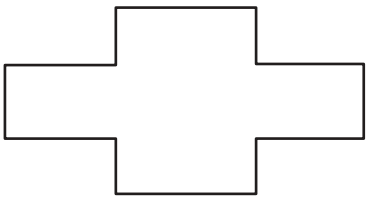

_____

6)

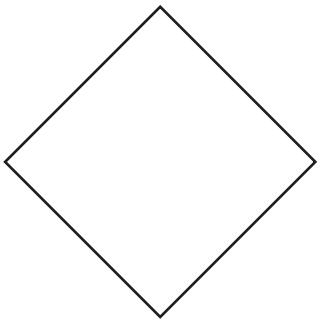

_____