Comparing Temperatures on Thermometers

Read the temperatures on each pair of thermometers and check the correct observation.

1)

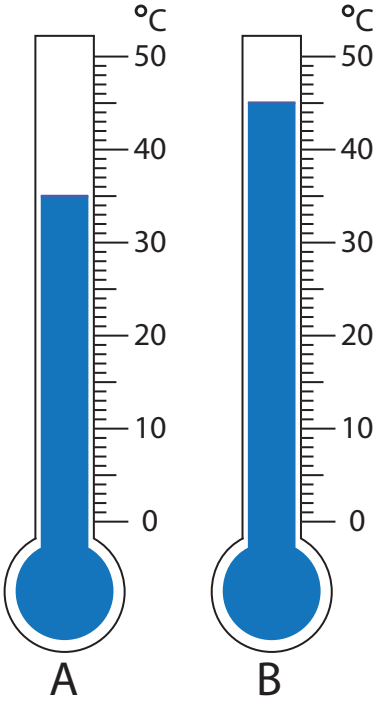

- ○ A reads a higher temperature than B.
- ○ B reads a higher temperature than A.

2)

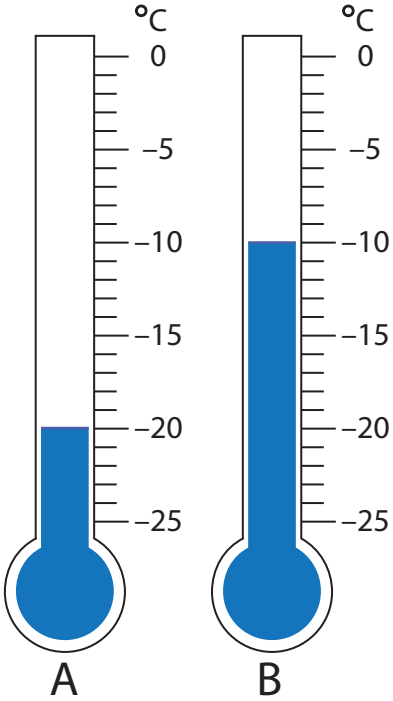

- ○ B reads a lower temperature than A.
- ○ A reads a lower temperature than B.

3)

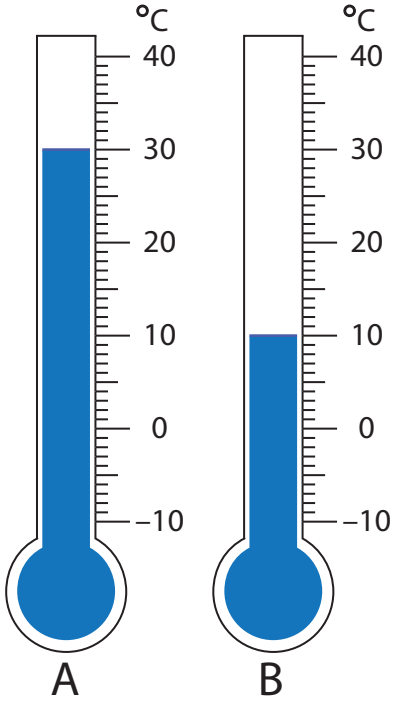

- ○ B reads a lower temperature than A.
- ○ B reads a higher temperature than A.

4)

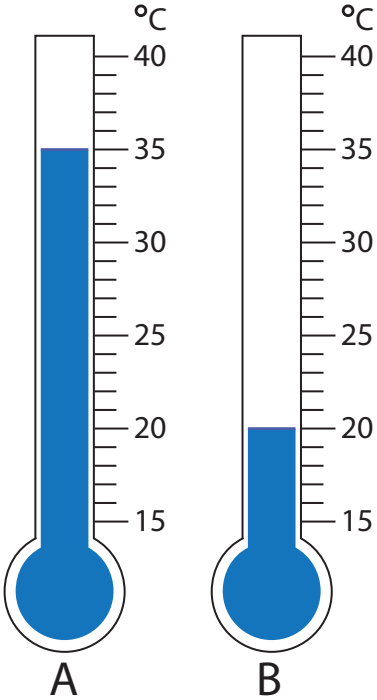

- ○ A reads a higher temperature than B.
- ○ A reads a lower temperature than B.

5)

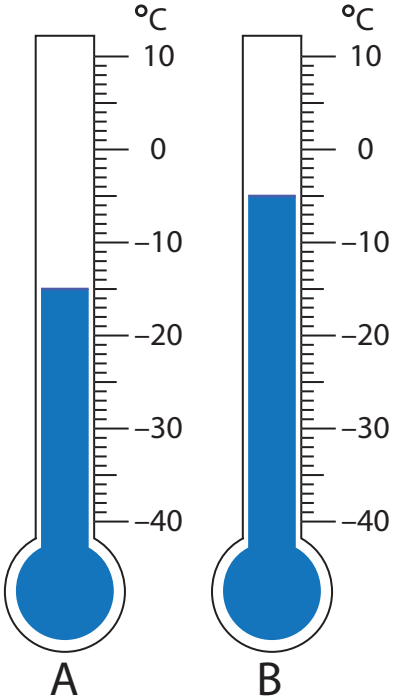

- ○ B reads a higher temperature than A.
- ○ A reads a higher temperature than B.

6)

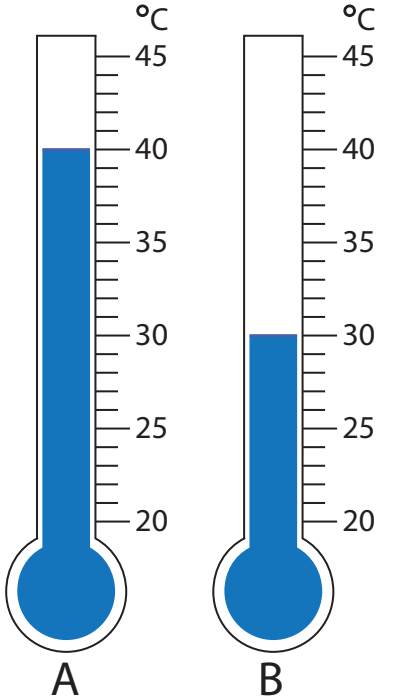

- ○ A reads a lower temperature than B.
- ○ B reads a lower temperature than A.