Rise and Fall in Temperatures

Find the new reading if the temperature

1)

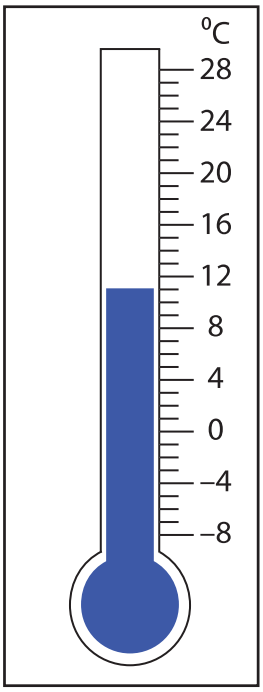

rises by 4 ^{0}C.

2)

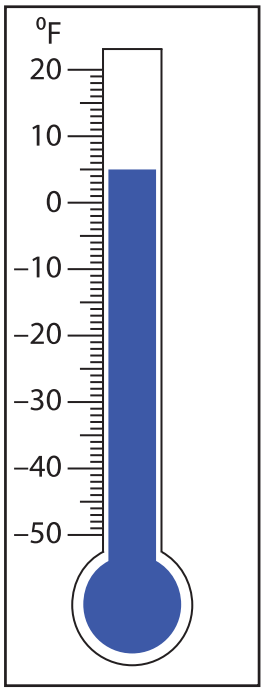

falls by 35 ^{0}F.

3)

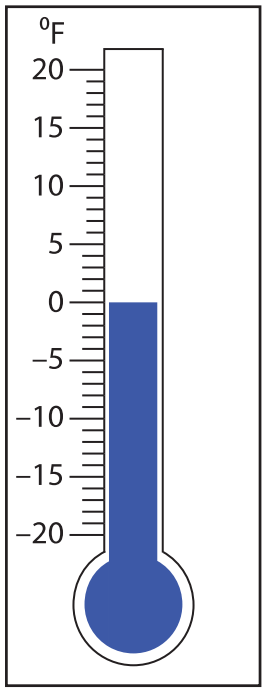

falls by 6 ^{0}F.

4)

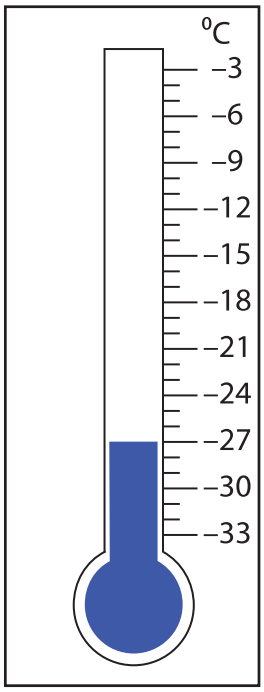

rises by 13 ^{0}C.

5)

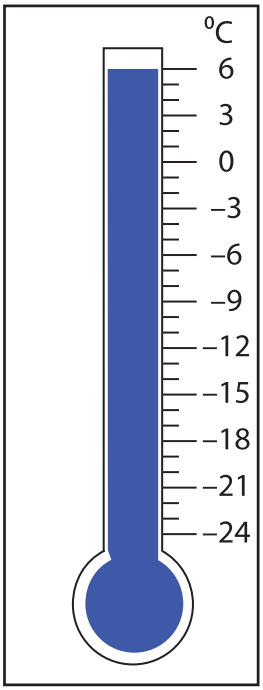

falls by 29 ^{0}C.

6)

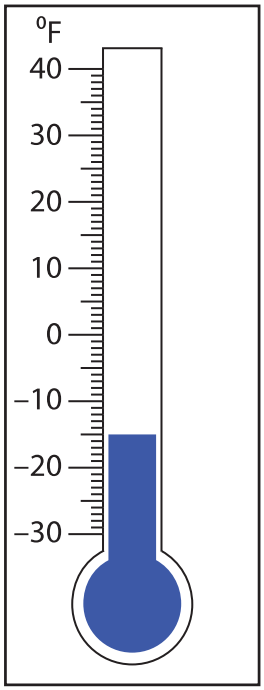

rises by 50 ^{0}F.

7)

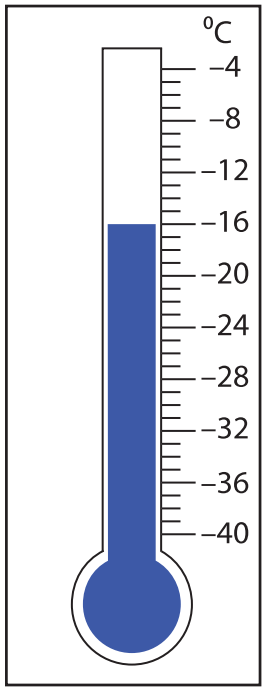

falls by 10 ^{0}C.

8)

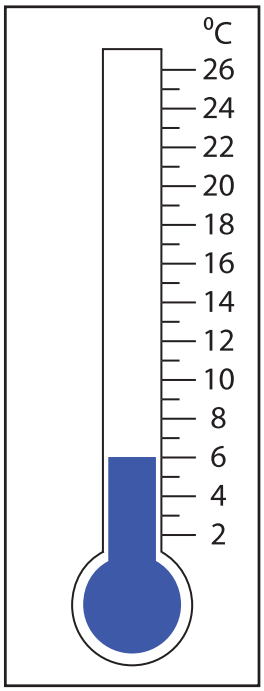

rises by 18 ^{0}C.