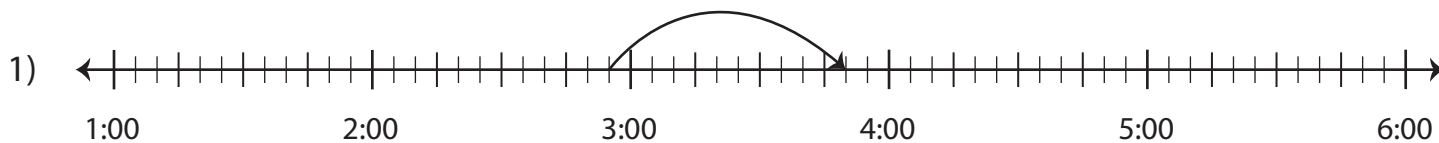



Elapsed Time

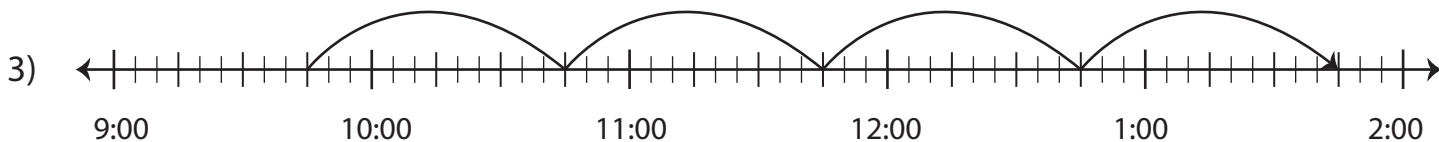
Read each number line and find the missing start time or end time.



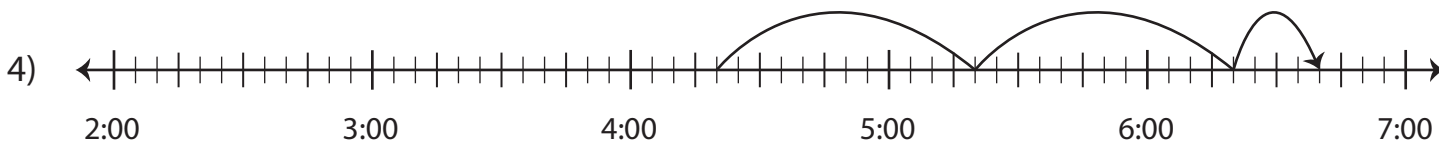
Start Time	End Time	Elapsed Time
	3:50 a.m.	55 minutes



Start Time	End Time	Elapsed Time
11:25 p.m.		1 hour and 15 minutes



Start Time	End Time	Elapsed Time
9:45 a.m.		4 hours



Start Time	End Time	Elapsed Time
	6:40 p.m.	2 hours and 20 minutes