# Volume of Mixed Prisms

Find the volume of each prism.

1)

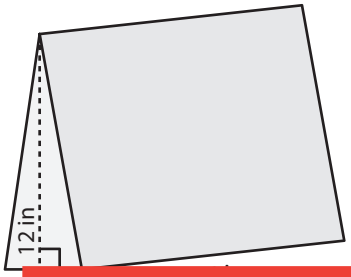


2)

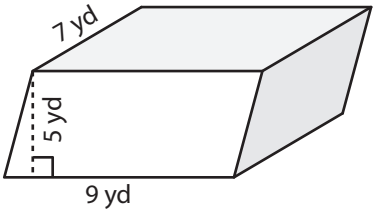


3)

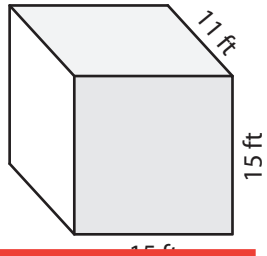


Preview

Become a member to unlock unrestricted access to both printable and online worksheets.

www.tutoringhour.com

4)

7)

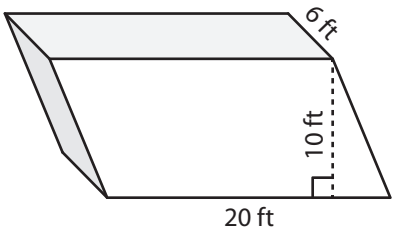


8)

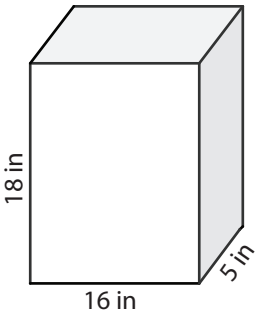


9)

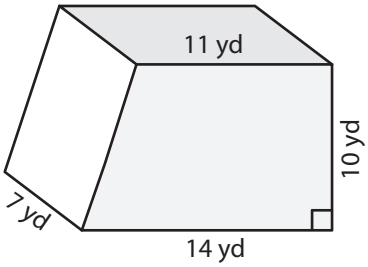