Measuring Weight | Metric Units

Write the weight of each individual object.

1)	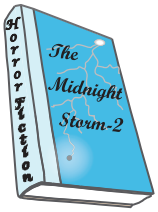 **700 g**	=	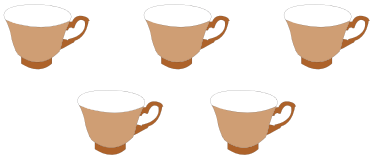	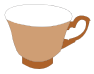	= _____ g
2)	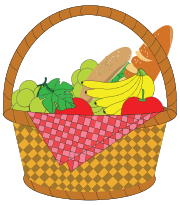 **3 kg**	=	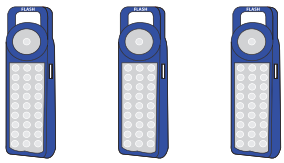	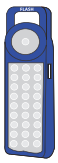	= _____ kg
3)	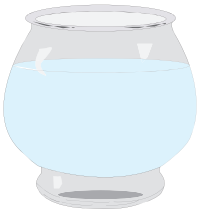 **4 kg**	=	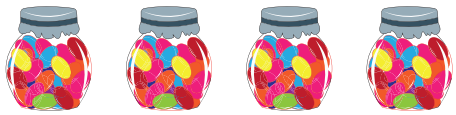	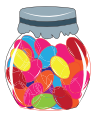	= _____ kg
4)	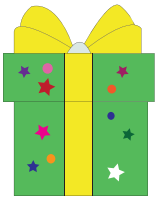 **200 g**	=	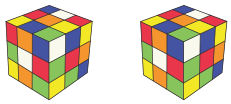	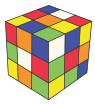	= _____ g
5)	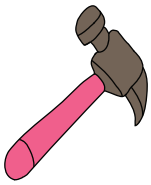 **800 g**	=	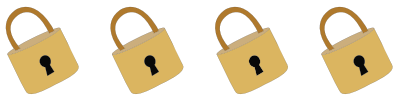	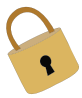	= _____ g