Measuring Weight | kg and g

Measure the weight of each object.

1)

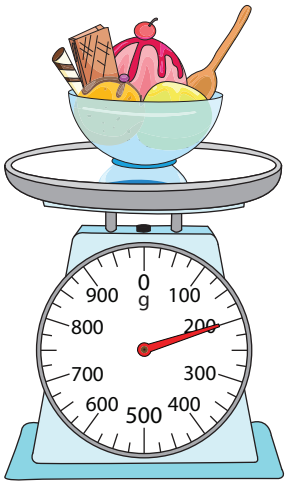

_____ g

2)

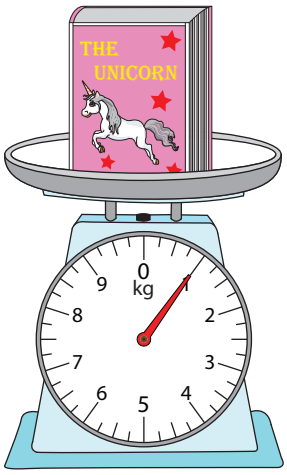

_____ kg

3)

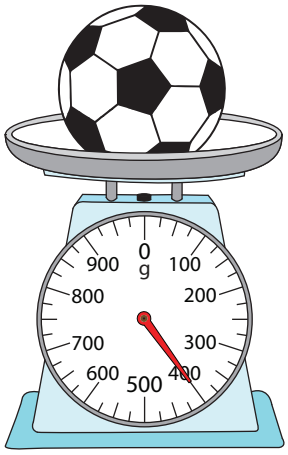

_____ g

4)

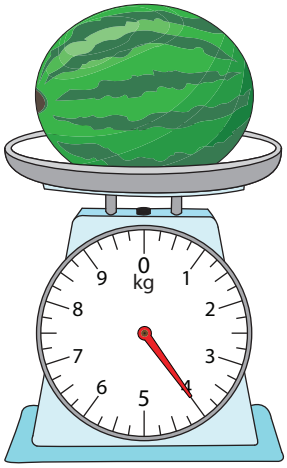

_____ kg

5)

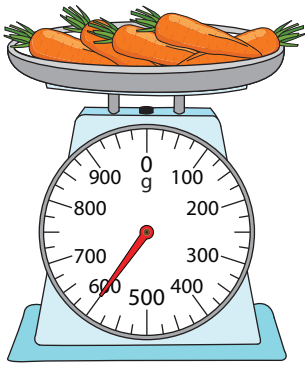

_____ g

6)

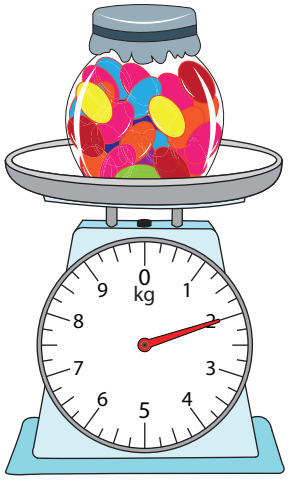

_____ kg

7)

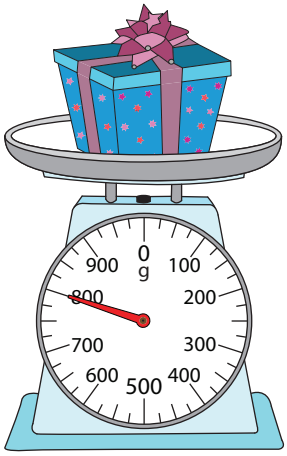

_____ g

8)

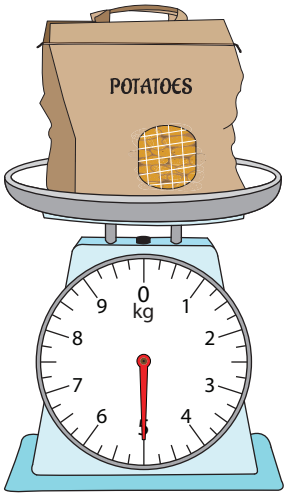

_____ kg

9)

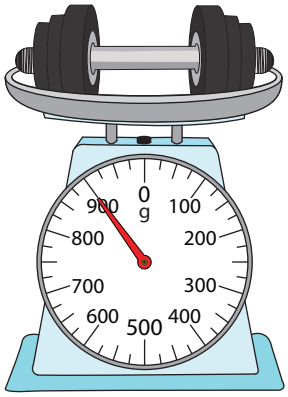

_____ g

Measuring Weight | kg and g

Answer key

Measure the weight of each object.

1)

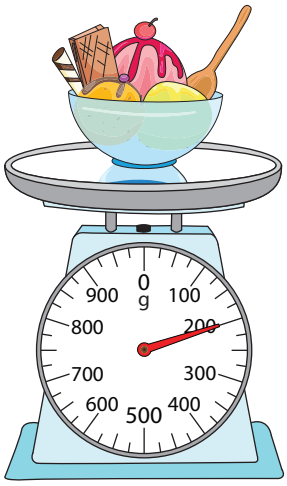

200 g

2)

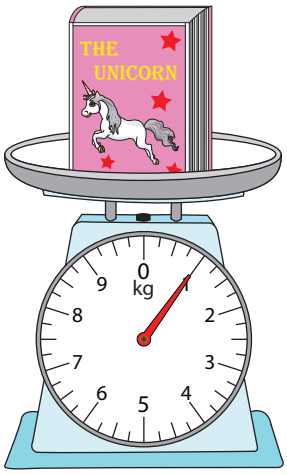

1 kg

3)

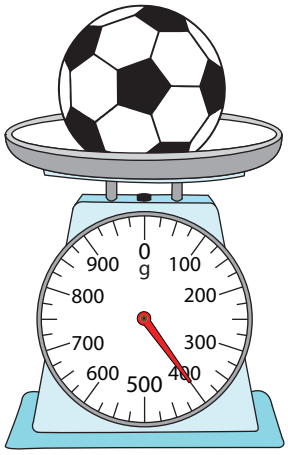

400 g

4)

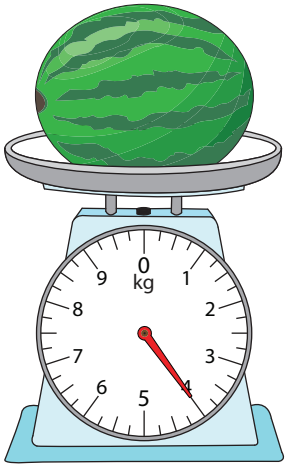

4 kg

5)

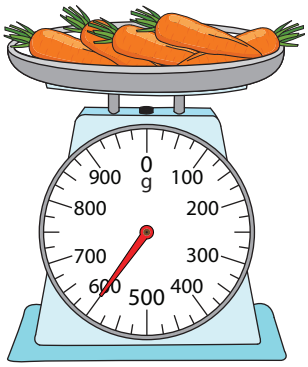

600 g

6)

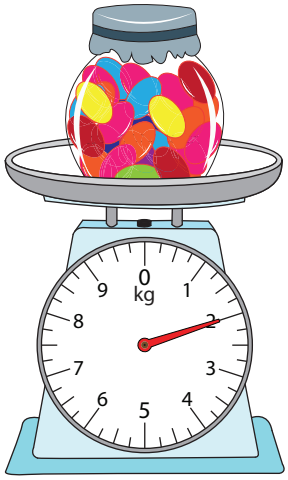

2 kg

7)

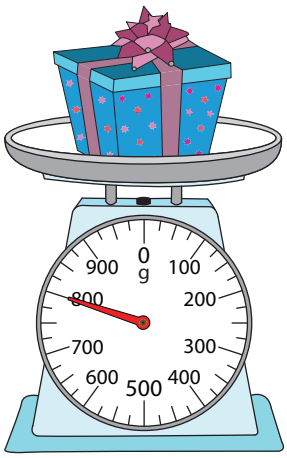

800 g

8)

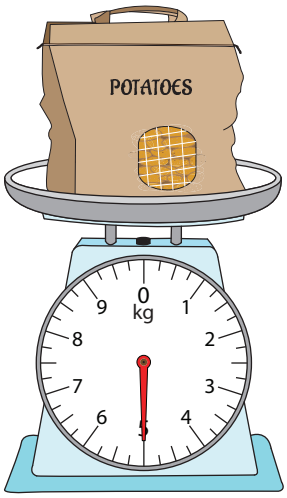

5 kg

9)

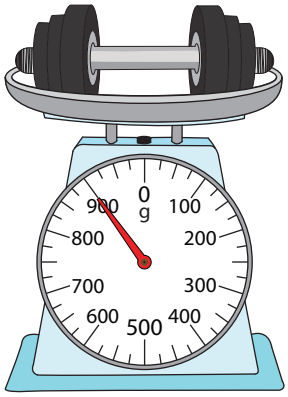

900 g