Measuring Weight | kg and g

Measure the weight of each object.

1)

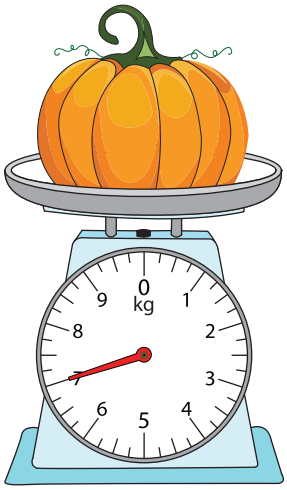

_____ kg

2)

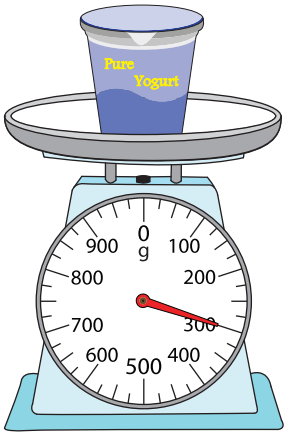

_____ g

3)

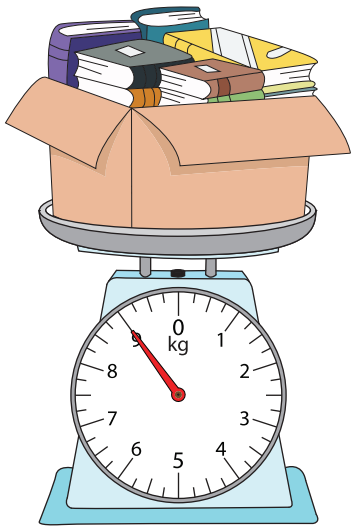

_____ kg

4)

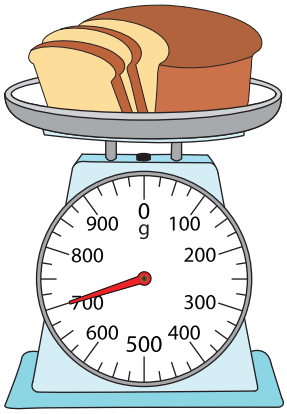

_____ g

5)

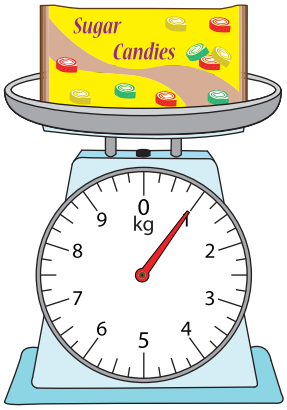

_____ kg

6)

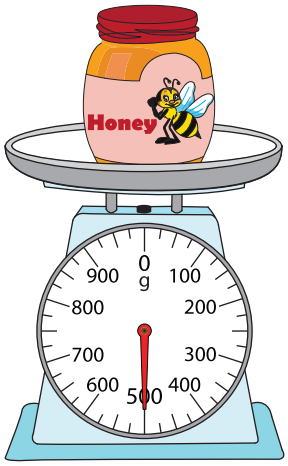

_____ g

7)

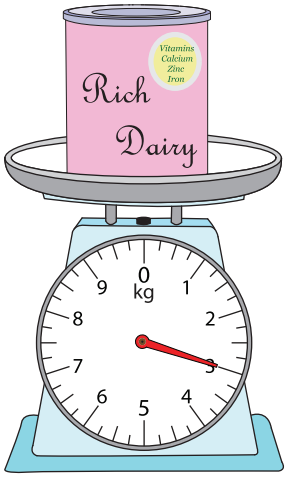

_____ kg

8)

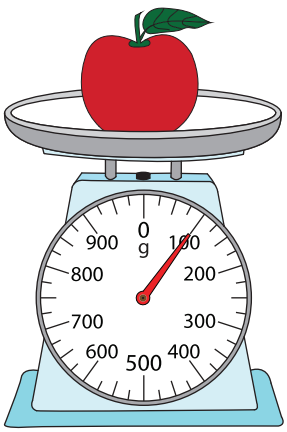

_____ g

9)

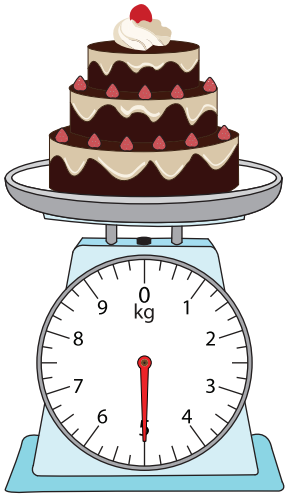

_____ kg