Horizontal and Vertical Cross Sections of 3D Shapes

Draw and name the cross sections formed when you slice the 3D shapes horizontally and vertically.

3D Shapes	Horizontal Slicing	Cross Section	Vertical Slicing	Cross Section
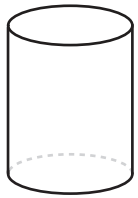	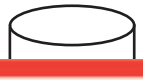		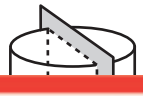	
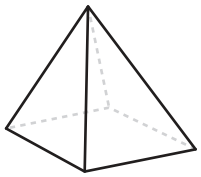				
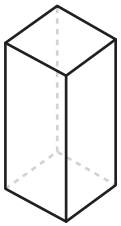				
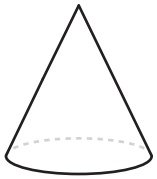	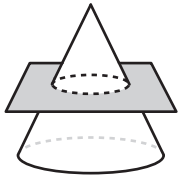		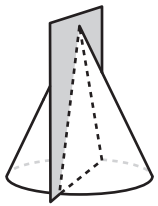	

Preview

Become a member to unlock unrestricted access to both printable and online worksheets.

www.tutoringhour.com