Faces, Edges, and Vertices

Write the number of faces, edges, and vertices and identify each 3D shape.

1)

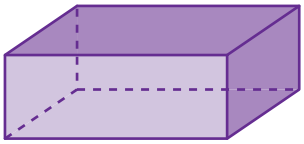

Faces	
Edges	
Vertices	

Name: _____

2)

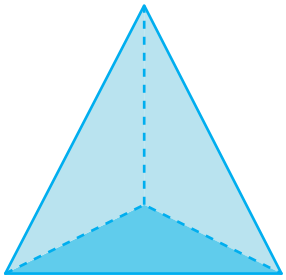

Faces	
Edges	
Vertices	

Name: _____

3)

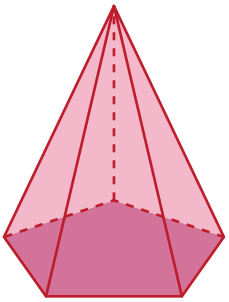

Faces	
Edges	
Vertices	

Name: _____

4)

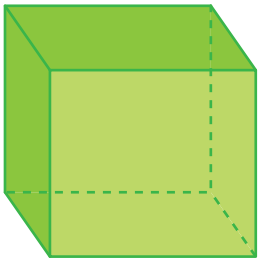

Faces	
Edges	
Vertices	

Name: _____

5)

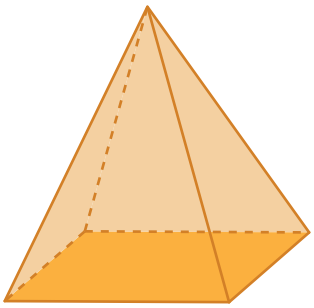

Faces	
Edges	
Vertices	

Name: _____

6)

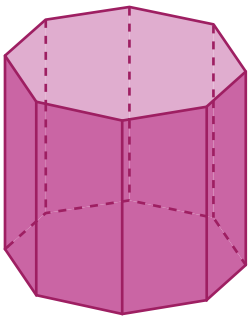

Faces	
Edges	
Vertices	

Name: _____