Making Ten

Answer Key

Draw additional counters to make 10. Write the number of counters added and complete the addition equation.

1)

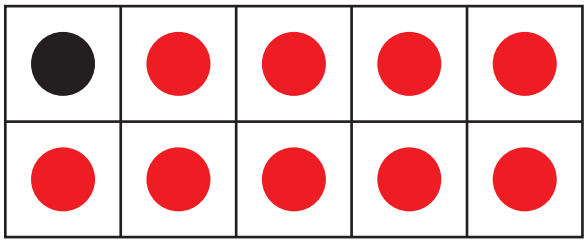

1 + **9** = 10

2)

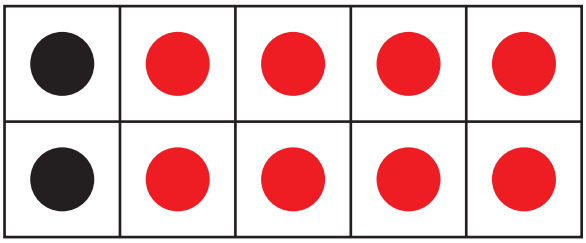

2 + **8** = 10

3)

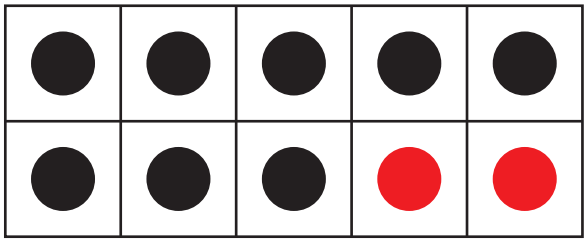

8 + **2** = 10

4)

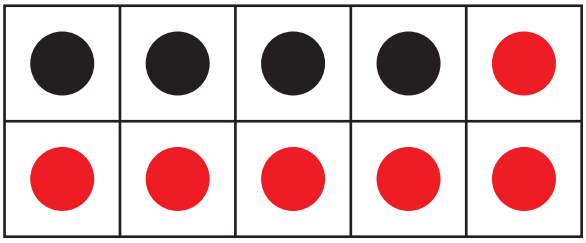

4 + **6** = 10

5)

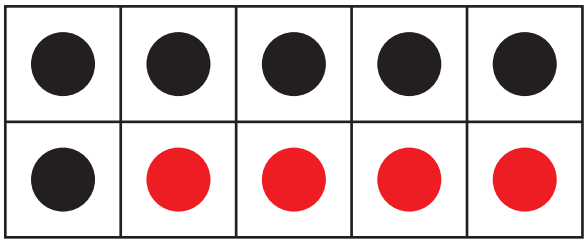

6 + **4** = 10

6)

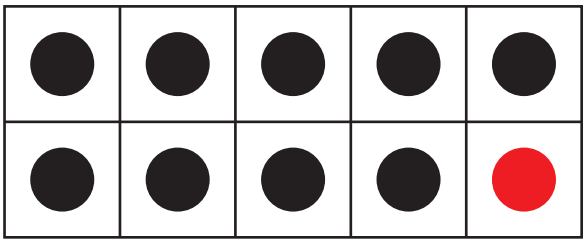

9 + **1** = 10

7)

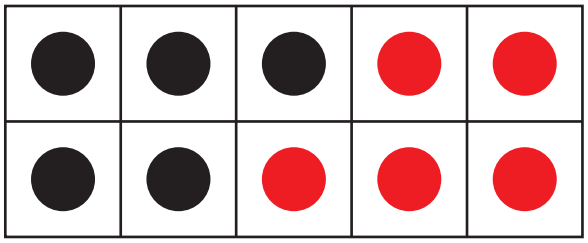

5 + **5** = 10

8)

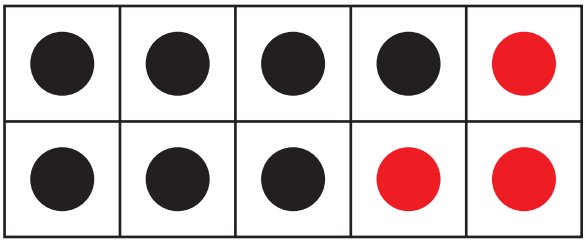

7 + **3** = 10