Number Line Addition | 0 - 10

Read each number line and solve the problem.

1) 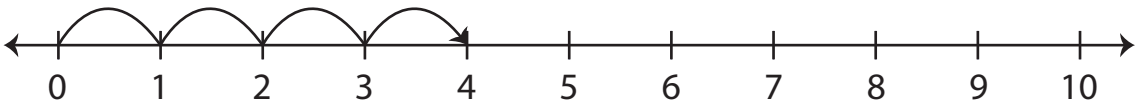

0 + 4 = _____

2)

3)

4)

Preview

Become a member to unlock unrestricted access to both printable and online worksheets.

www.tutoringhour.com

5) 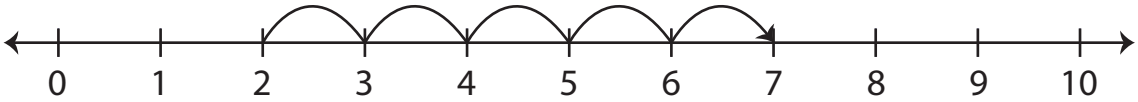

2 + 5 = _____

6) 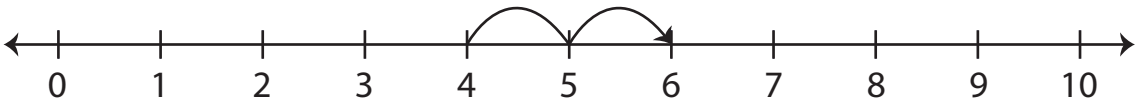

4 + 2 = _____