Addition within 10

Answer Key

Count the pictures and write the sum.

1)

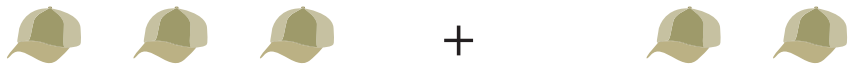

+ = 5

2)

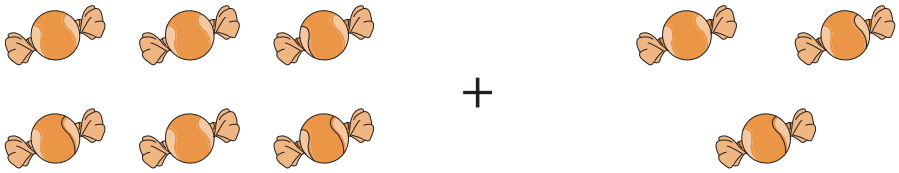

+ = 9

3)

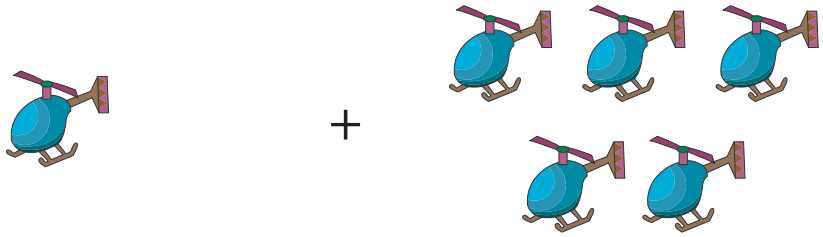

+ = 6

4)

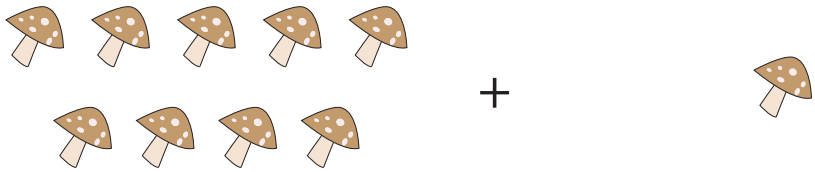

+ = 10

5)

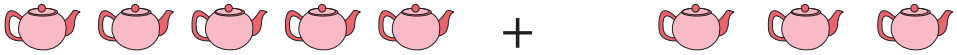

+ = 8