Addition within 10

Answer Key

Count the pictures and write the sum.

1)

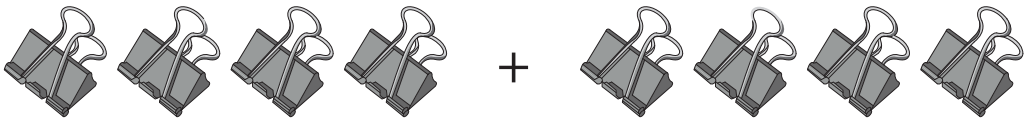

+ = 8

2)

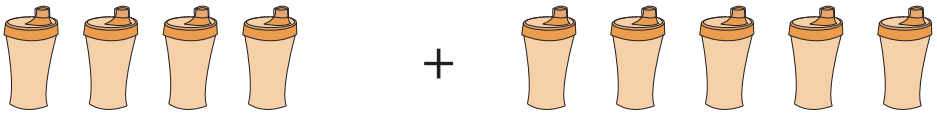

+ = 9

3)

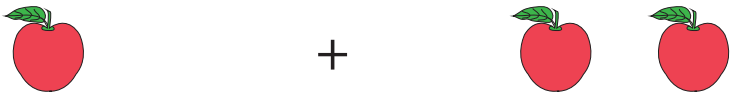

+ = 3

4)

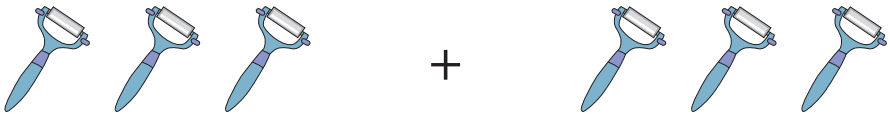

+ = 6

5)

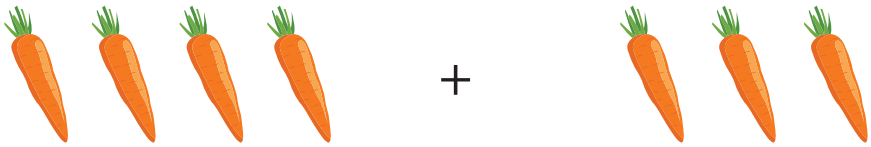

+ = 7