Simplifying Algebraic Expressions

Simplify the algebraic expression and find the perimeter of each shape.

1)

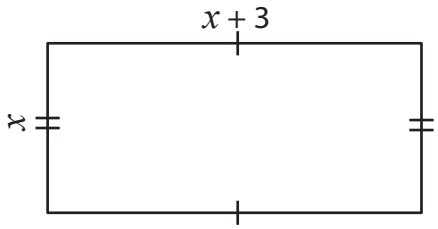

2)

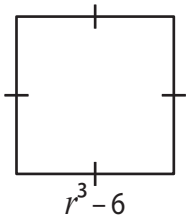

P

3)

Preview

Become a member to unlock unrestricted access to both printable and online worksheets.

www.tutoringhour.com

P

5)

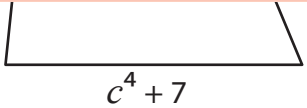

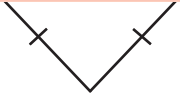

Perimeter = _____

Perimeter = _____

7) Find the perimeter of a quadrilateral whose sides measure $m^2 + 6$, $m + 4$, m^2, and $2m + 1$.

_____