Reading a Protractor

Read each protractor and match it to the correct angle measure.

1)

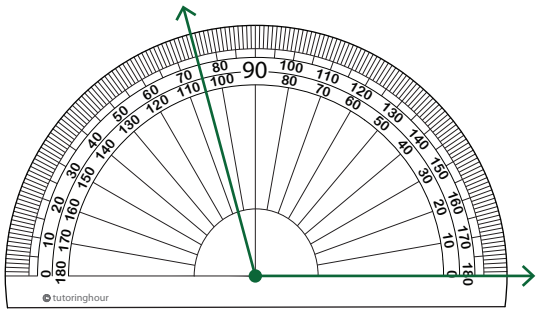

27^0

2)

3)

4)

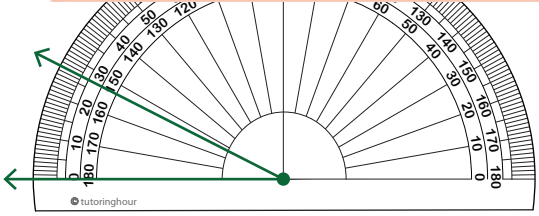

66^0

5)

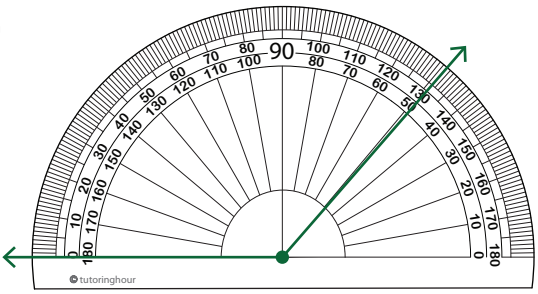

150^0

Preview

Become a member to unlock unrestricted access to both printable and online worksheets.

www.tutoringhour.com