Pairs of Angles

Answer Key

In each figure, identify ∠1 and ∠2 as adjacent, vertical, or linear.

1)

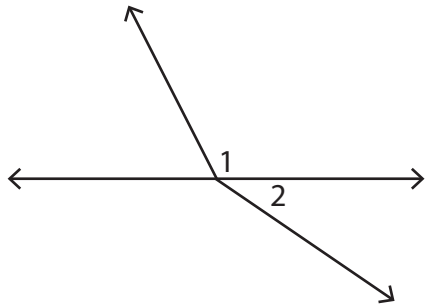

adjacent angles .

2)

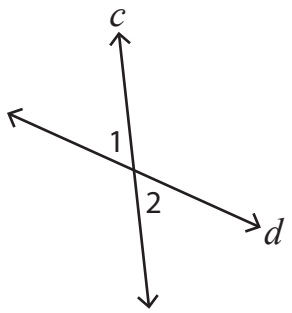

c and d are straight lines.

vertical angles .

3)

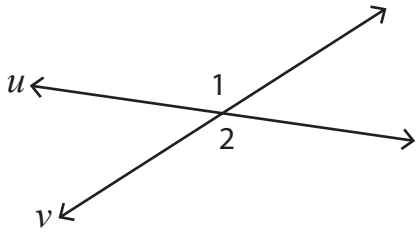

u and v are straight lines.

vertical angles .

4)

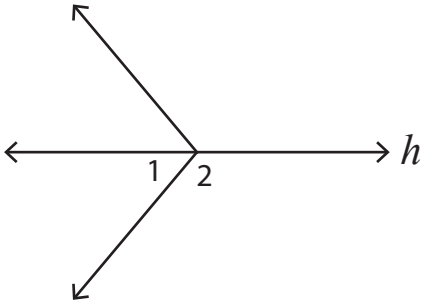

h is a straight line.

adjacent and linear angles .

5)

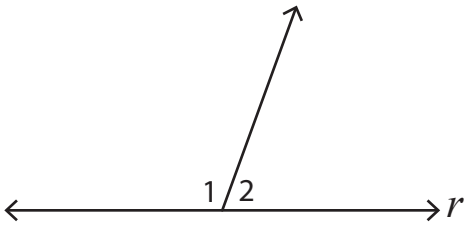

r is a straight line.

adjacent and linear angles .

6)

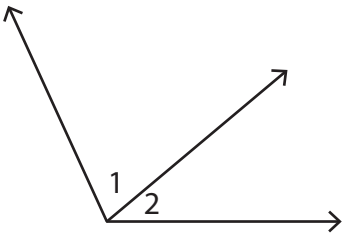

adjacent angles .