Counting Squares

Find the area of the shape in each grid. Compare the areas using >,<, or =.

☐ = 1 ft^2

1)

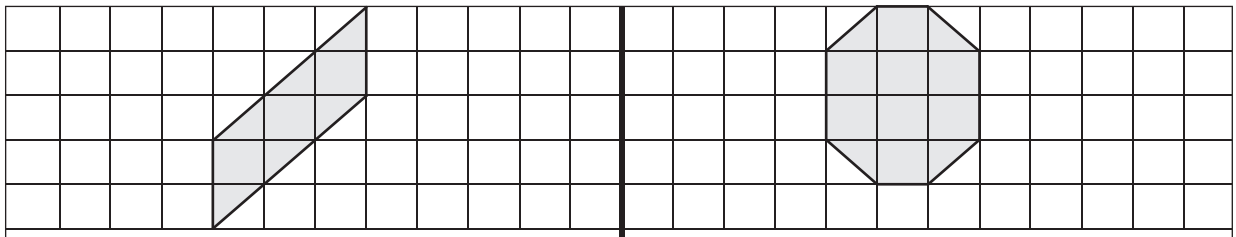

Area = _____ | Area = _____

Preview

Become a member to unlock unrestricted access to both printable and online worksheets.

www.tutoringhour.com

area of the hexagon ☐ area of the quadrilateral.

4)

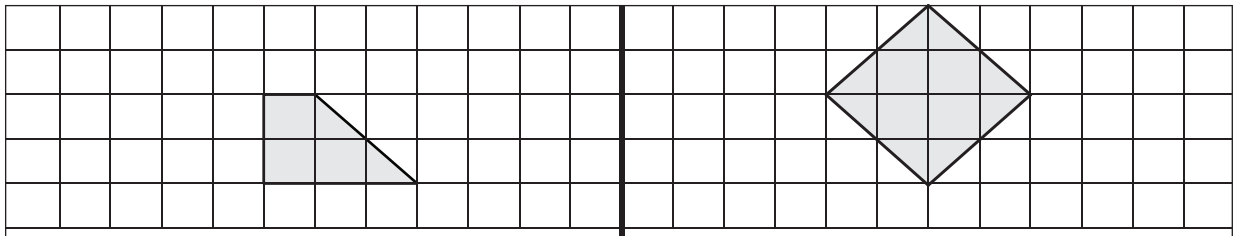

Area = _____ | Area = _____

area of the trapezoid ☐ area of the rhombus.