Counting Squares

Find the area of the shape in each grid. Compare the areas using >,<, or =.

☐ = 1 in²

1)

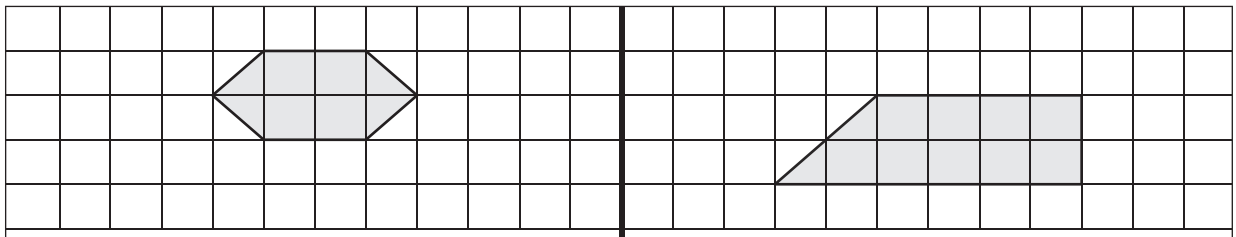

Area = _____ | Area = _____

2

3

Preview

Become a member to unlock unrestricted access to both printable and online worksheets.

www.tutoringhour.com

area of the pentagon ☐ area of the triangle

4)

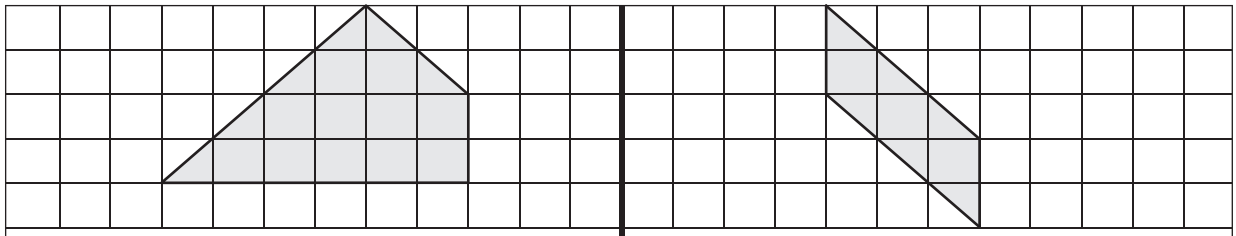

Area = _____ | Area = _____

area of the quadrilateral ☐ area of the parallelogram