Counting Squares

Answer Key

Find the area of the shaded region in each grid.

☐ = 1 square unit

1)

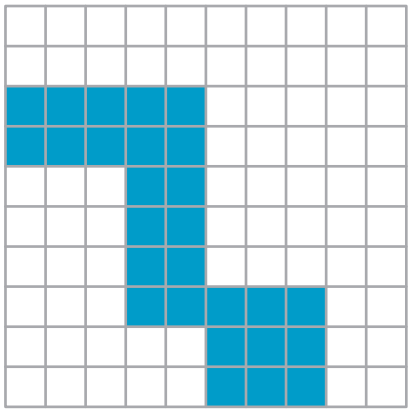

Area = 27 square units

2)

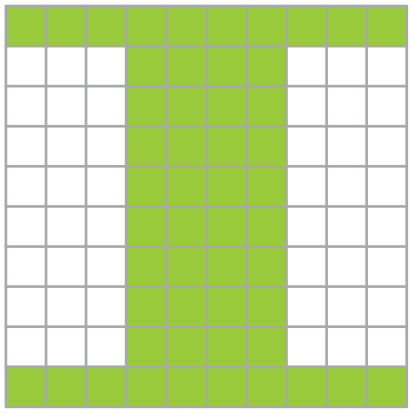

Area = 52 square units

3)

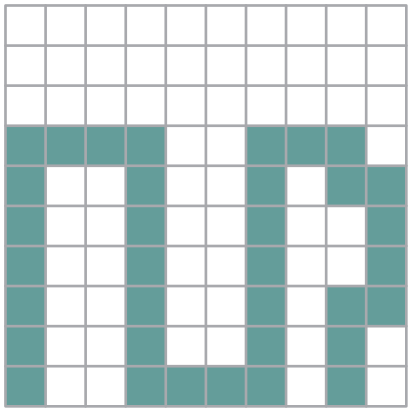

Area = 35 square units

4)

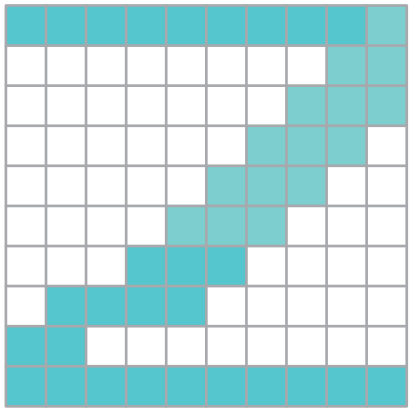

Area = 43 square units

5)

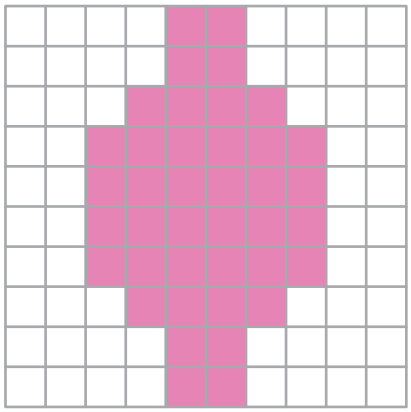

Area = 40 square units

6)

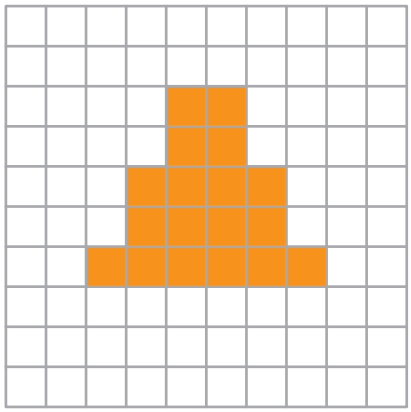

Area = 18 square units