Counting Squares

Find the area of the shaded region in each grid.

☐ = 1 square unit

1)

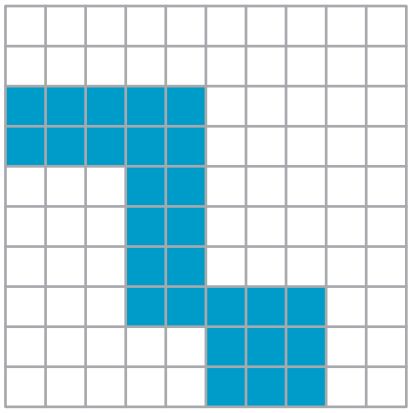

Area = _____ square units

2)

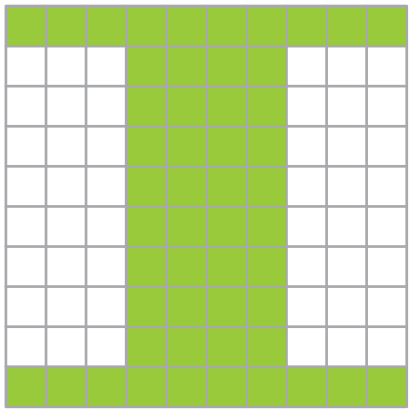

Area = _____ square units

3)

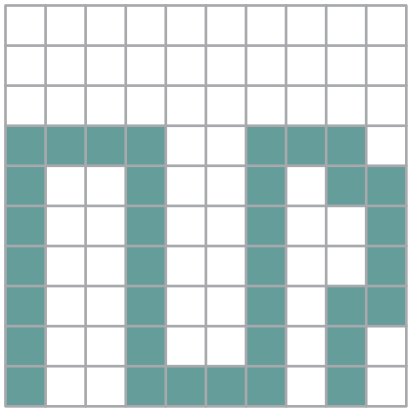

Area = _____ square units

4)

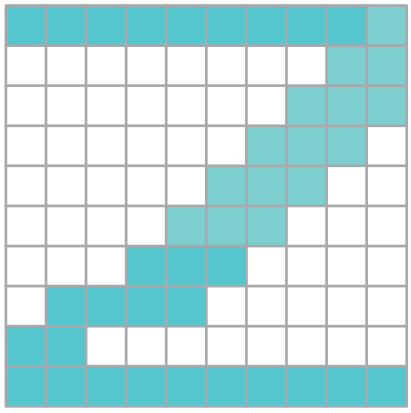

Area = _____ square units

5)

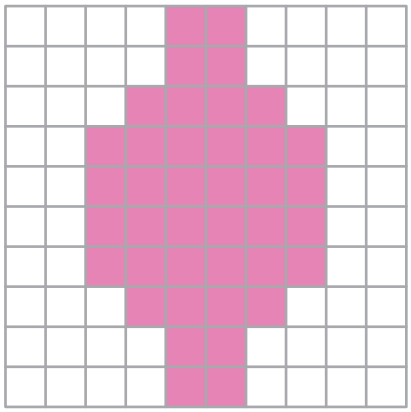

Area = _____ square units

6)

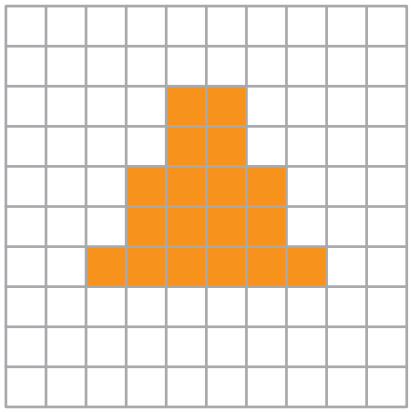

Area = _____ square units