Counting Squares

Answer Key

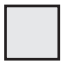

Calculate the area of each shape by counting the squares.

= 1 ft²

1)

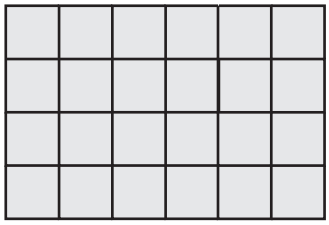

Area = 24 ft²

2)

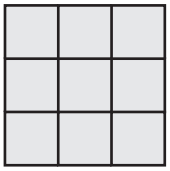

Area = 9 ft²

3)

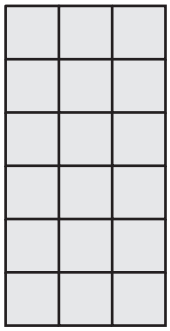

Area = 18 ft²

4)

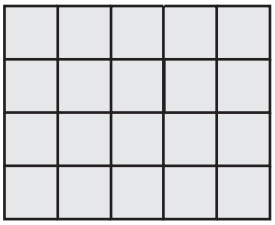

Area = 20 ft²

5)

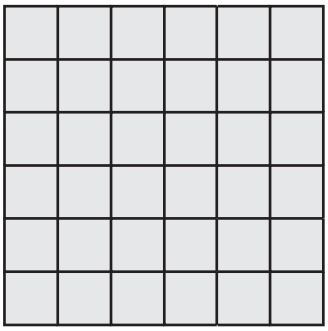

Area = 36 ft²

6)

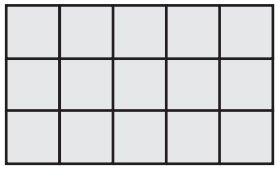

Area = 15 ft²

7)

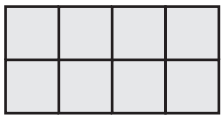

Area = 8 ft²

8)

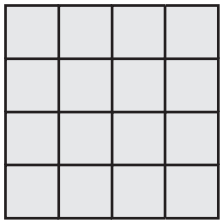

Area = 16 ft²

9)

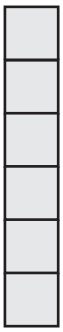

Area = 6 ft²

10)

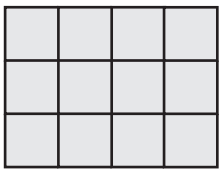

Area = 12 ft²

11)

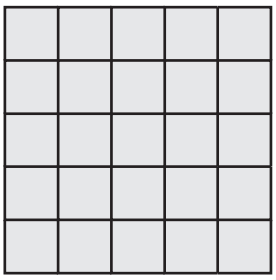

Area = 25 ft²

12)

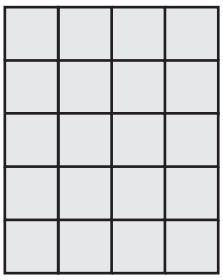

Area = 20 ft²