Rectangles | Area and Perimeter

Answer Key

Find the area and perimeter of each rectangle.

1)

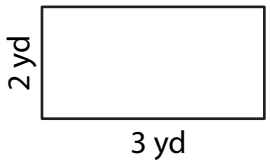

Area = **6 yd²**

Perimeter = **10 yd**

2)

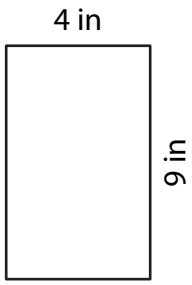

Area = **36 in²**

Perimeter = **26 in**

3)

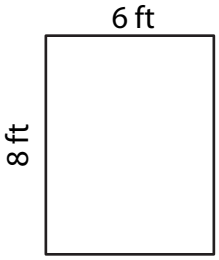

Area = **48 ft²**

Perimeter = **28 ft**

4)

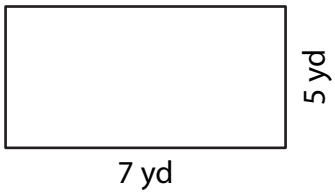

Area = **35 yd²**

Perimeter = **24 yd**

5)

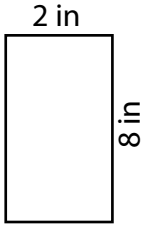

A picture frame measures 8 inches in length and 2 inches in width. What is the area and perimeter of the frame?

Area = **16 square inches**

Perimeter = **20 inches**

6)

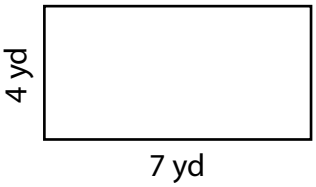

Jack's garden has a rectangular plot with dimensions 7 yards by 4 yards. What is the area and perimeter of his garden?

Area = **28 square yards**

Perimeter = **22 yards**