Rectangles | Area and Perimeter

Find the area and perimeter of each rectangle.

1)

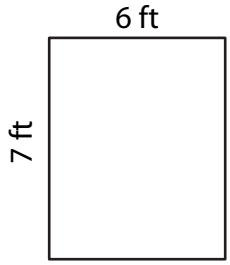

Area = _____

Perimeter = _____

2)

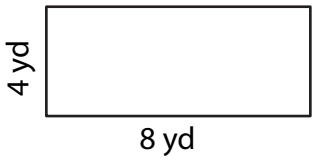

Area = _____

Perimeter = _____

3)

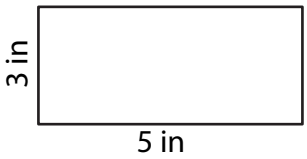

Area = _____

Perimeter = _____

4)

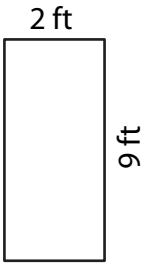

Area = _____

Perimeter = _____

5)

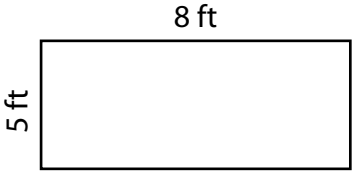

A rectangular piece of fabric is 8 feet long and 5 feet wide. Determine its area and perimeter.

Area = _____

Perimeter = _____

6)

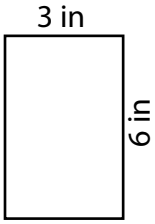

Mia is creating flashcards for her study sessions. Each index card is 5 inches long and 3 inches wide. What is the area and perimeter of each index card?

Area = _____

Perimeter = _____