Rectangles | Area and Perimeter

Answer Key

Find the area and perimeter of each rectangle.

1)

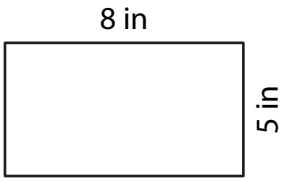

Area = **40 in²**

Perimeter = **26 in**

2)

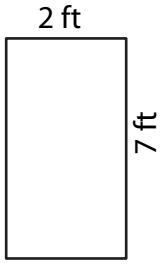

Area = **14 ft²**

Perimeter = **18 ft**

3)

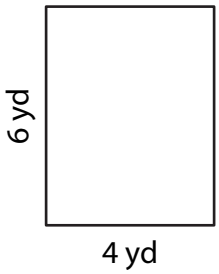

Area = **24 yd²**

Perimeter = **20 yd**

4)

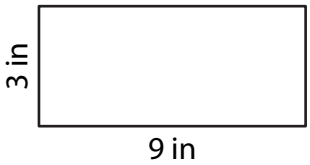

Area = **27 in²**

Perimeter = **24 in**

5)

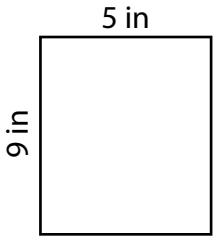

In a classroom, each student is given a rectangular piece of paper to create flags. If the paper measures 9 inches by 5 inches, what is the area and perimeter of each student's flag?

Area = **45 square inches**

Perimeter = **28 inches**

6)

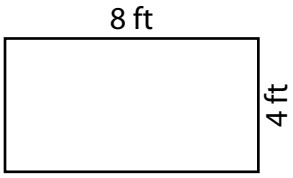

A bookshelf has a length of 8 feet and a width of 4 feet. What is the total area and perimeter of bookshelf?

Area = **32 square feet**

Perimeter = **24 feet**