Area of a Rhombus

Find the area of each rhombus.

1)

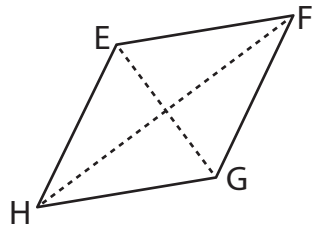

2)

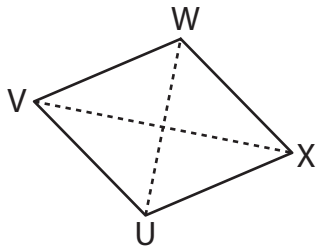

3)

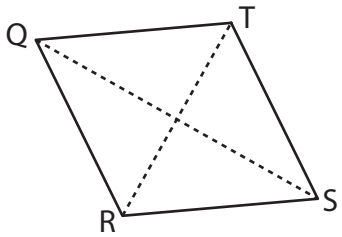

Preview

Become a member to unlock unrestricted access to both printable and online worksheets.

www.tutoringhour.com

4)

7)

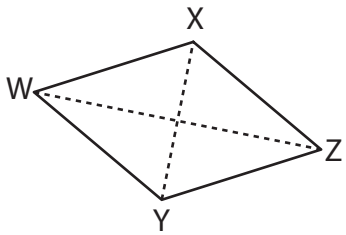

XY = 11 yd, WZ = 20 yd

Area = _____

8)

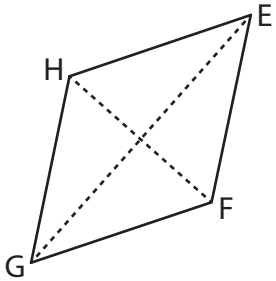

GE = 14 ft, HF = 8 ft

Area = _____

9)

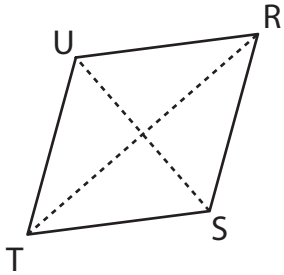

RT = 12 in, US = 8 in

Area = _____