Area of Scalene Triangles | Integers

Answer Key

Find the area of each scalene triangle. Round your answer to two decimal places.

1)

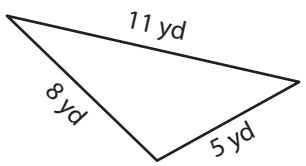

Area = **18.33 yd²**

2)

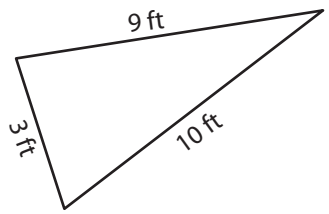

Area = **13.27 ft²**

3)

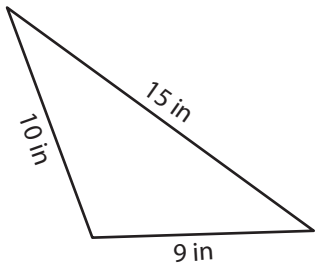

Area = **43.63 in²**

4)

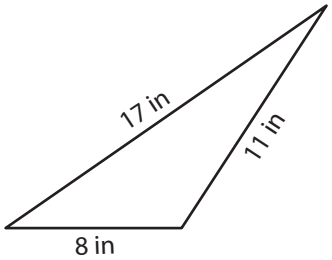

Area = **35.5 in²**

5)

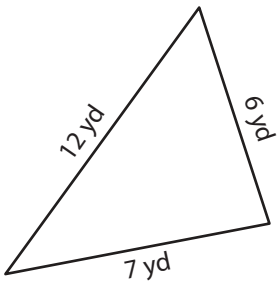

Area = **14.95 yd²**

6)

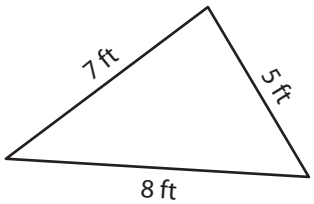

Area = **17.32 ft²**

7)

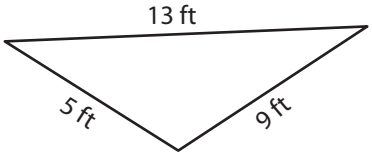

Area = **16.07 ft²**

8)

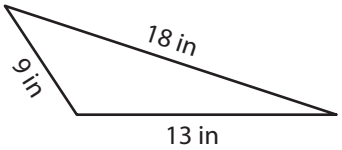

Area = **55.5 in²**

9)

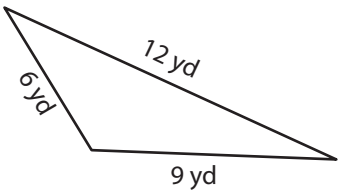

Area = **26.14 yd²**