Reading and Interpreting Scaled Bar Graphs

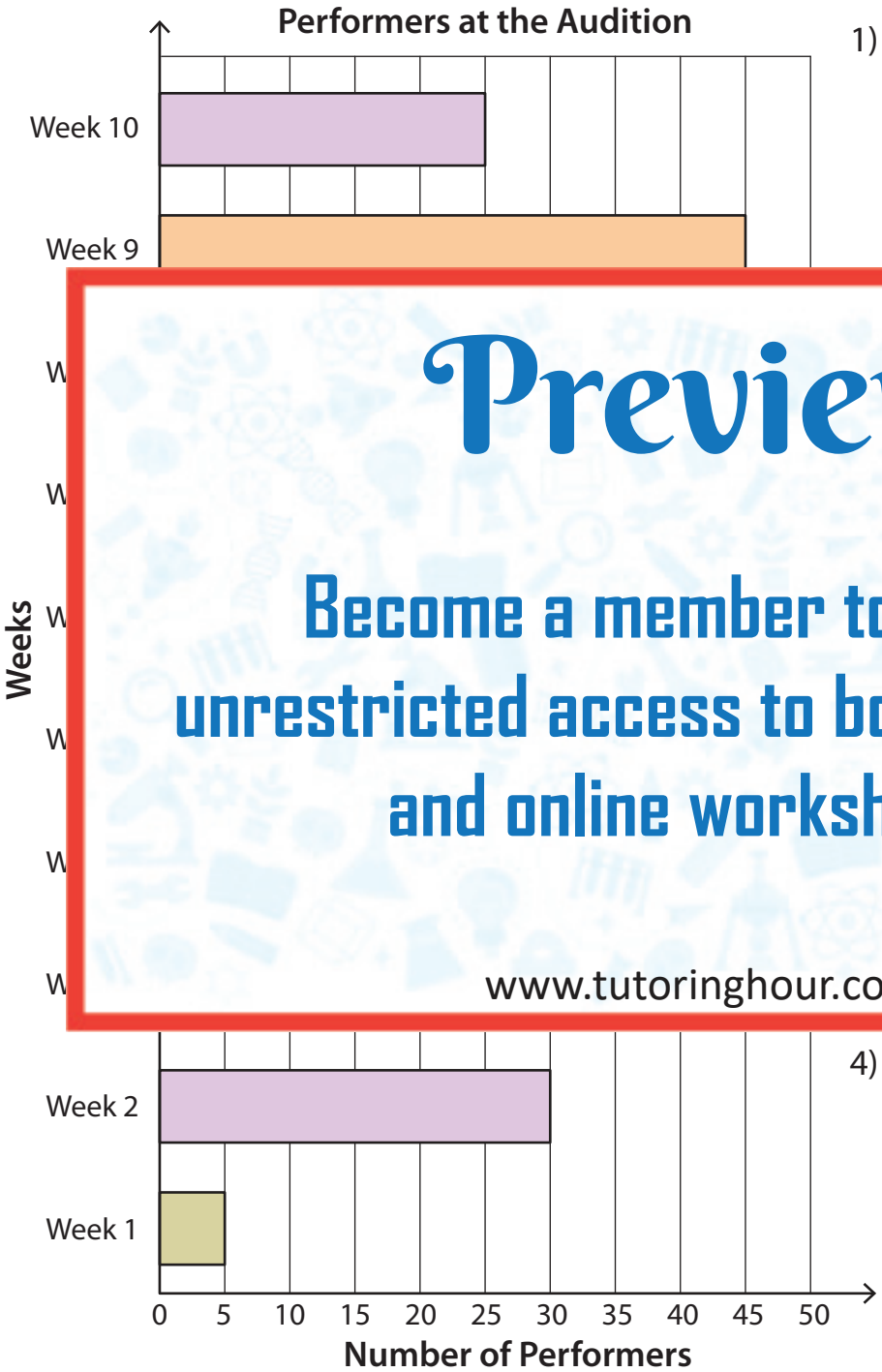

A theater club's audition process lasted 10 weeks. The bar graph shows the number of performers invited to audition each week. Read the graph and answer the questions that follow.

1) Which week had the fewest performers?

_____

r of

_____

4) How many performers in all auditioned in the last two weeks?

_____

5) Name the two consecutive weeks that saw a total of 90 performers audition.

_____

Preview

Become a member to unlock unrestricted access to both printable and online worksheets.

www.tutoringhour.com