Reading and Interpreting Bar Graphs

1)

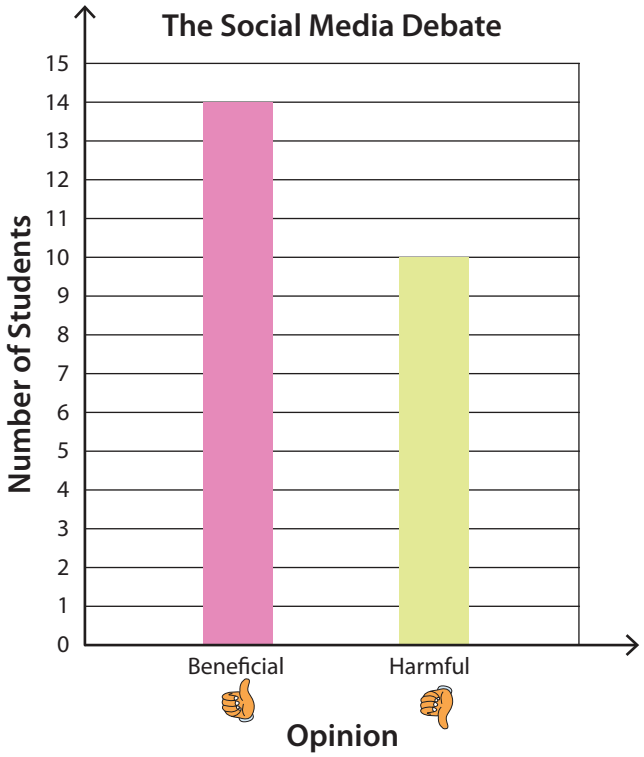

Mr. Dave surveyed the opinions of his students about social media sites. The bar graph shows the number of students who think social media sites are "beneficial" and the number of those who think these sites are "harmful." Study the graph and answer the questions.

Opinion	Beneficial	Harmful
Number of Students		

2)

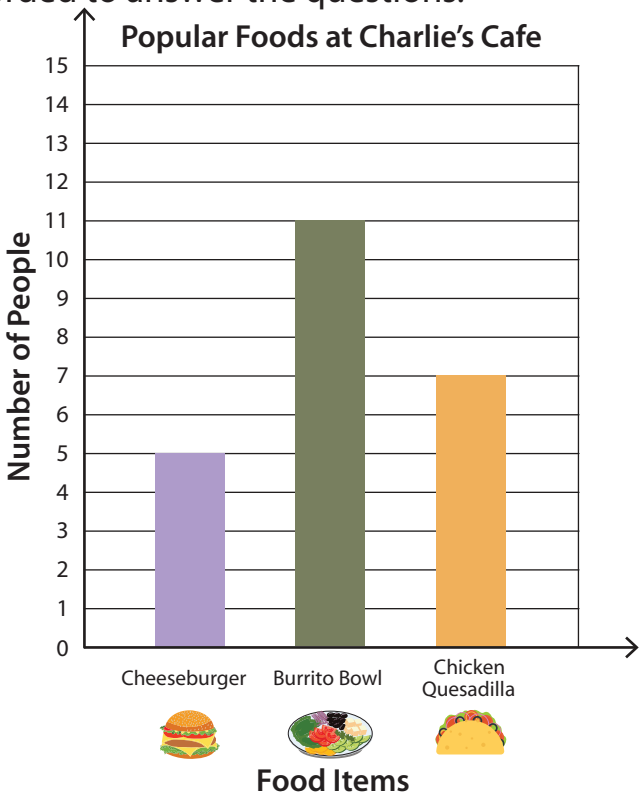

The bar graph illustrates the three foods that were ordered the most at Charlie's cafe in a day. Study the graph and use the information recorded to answer the questions.

1) Name the most ordered food.

_____

2) How many people ordered either 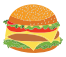 or 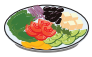 ?

_____

3) How many more orders were placed for 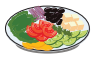 than 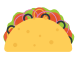 ?

_____