Base Ten Blocks

Write the number formed by each set of base ten blocks.

1)

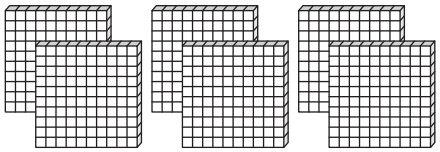

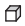

_____

2)

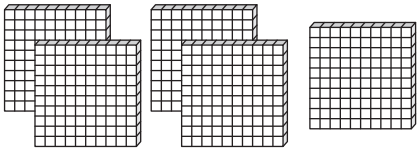

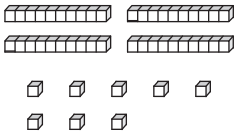

_____

3)

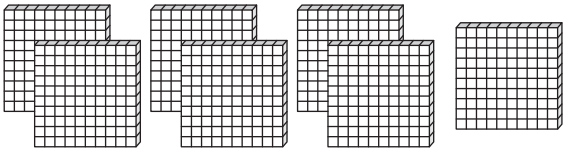

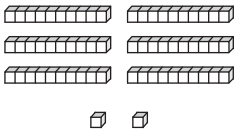

_____

4)

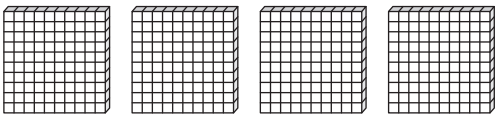

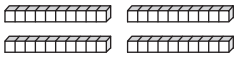

_____

5)

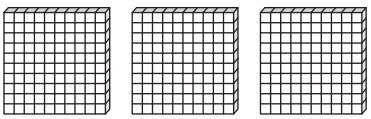

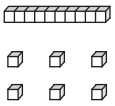

_____

6)

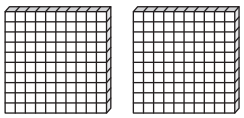

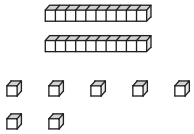

_____