Base Ten Blocks

Write the number formed by each set of base ten blocks.

1)

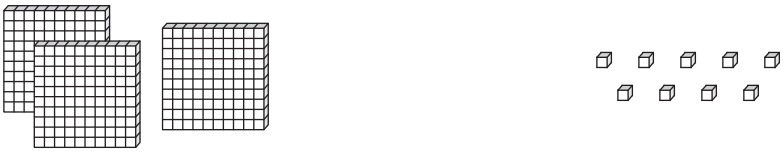

_____

2)

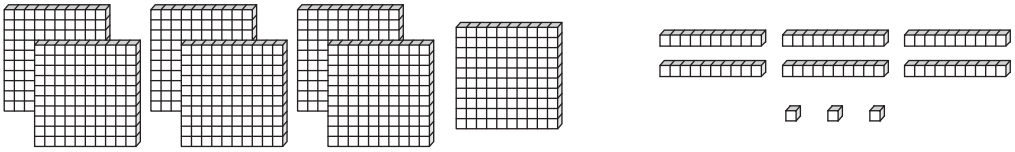

_____

3)

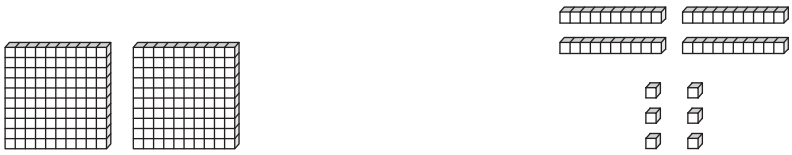

_____

4)

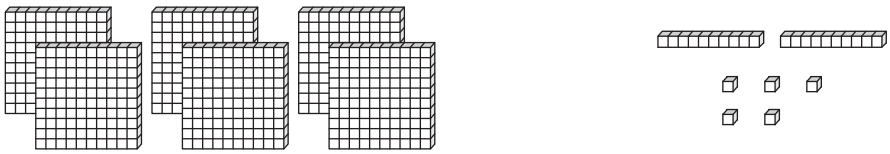

_____

5)

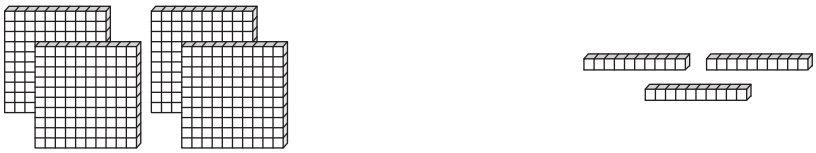

_____

6)

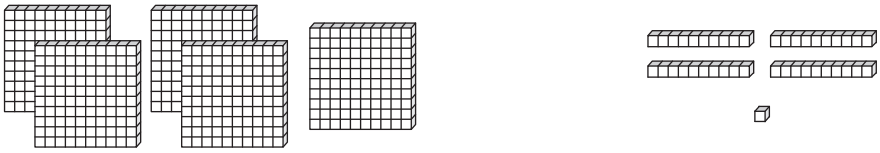

_____