Capacity

Answer Key

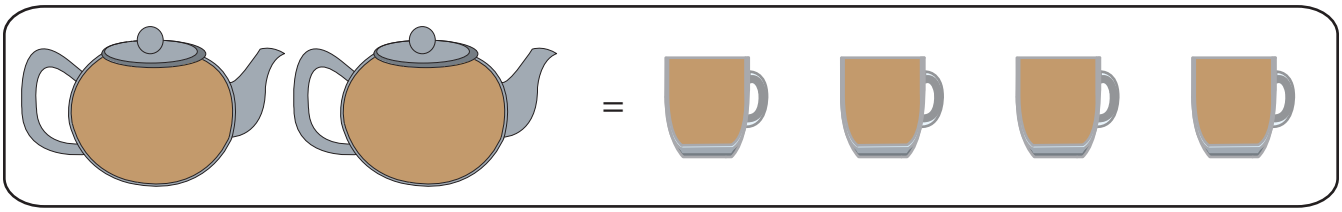

A) Observe the comparisons and select the appropriate option based on the key provided.

1) 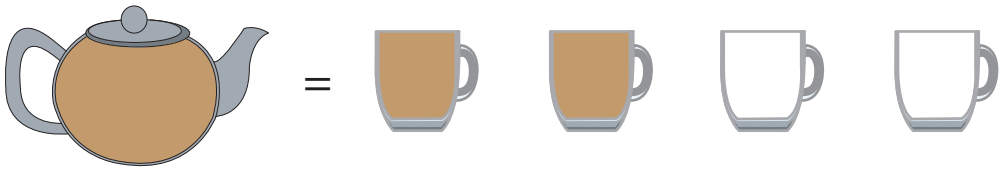 ☑ Yes ☐ No

2) 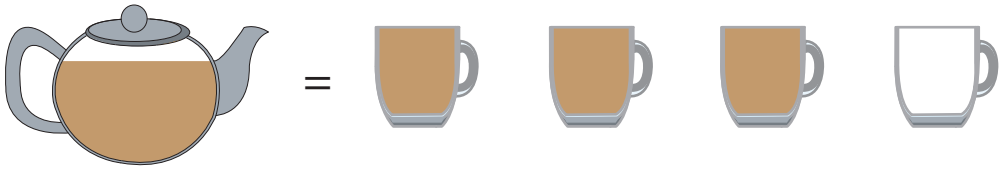 ☐ Yes ☑ No

3) 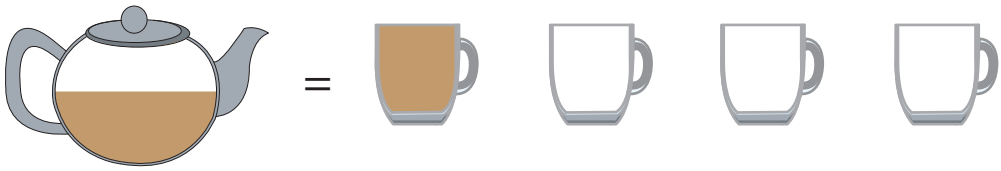 ☑ Yes ☐ No

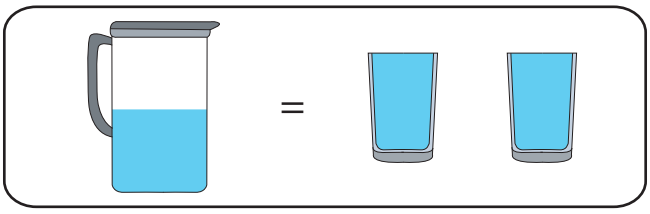

B) Based on the provided key and the water level in each jug, determine how many glasses can be filled and color the glasses accordingly.

1) 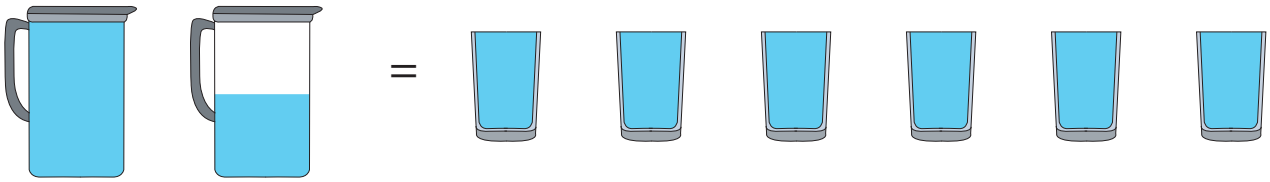

2) 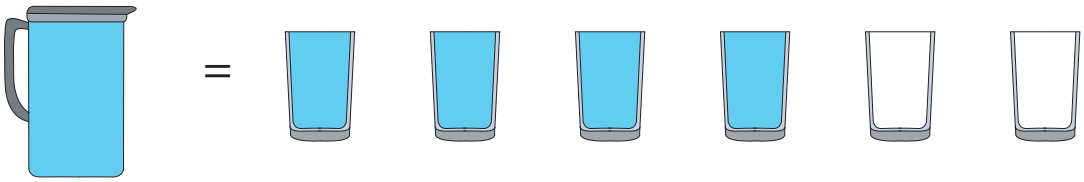